Department of Computer Engineering Techniques (Stage: 4)

Advance Computer Technologies

Dr.: Mayas Aljibawi

CACHE ORGANIZATION

There are three types of cache organization:

1- Direct Mapping

2- Fully Associative Mapping

3- Set Associative Mapping

1- Direct Mapping

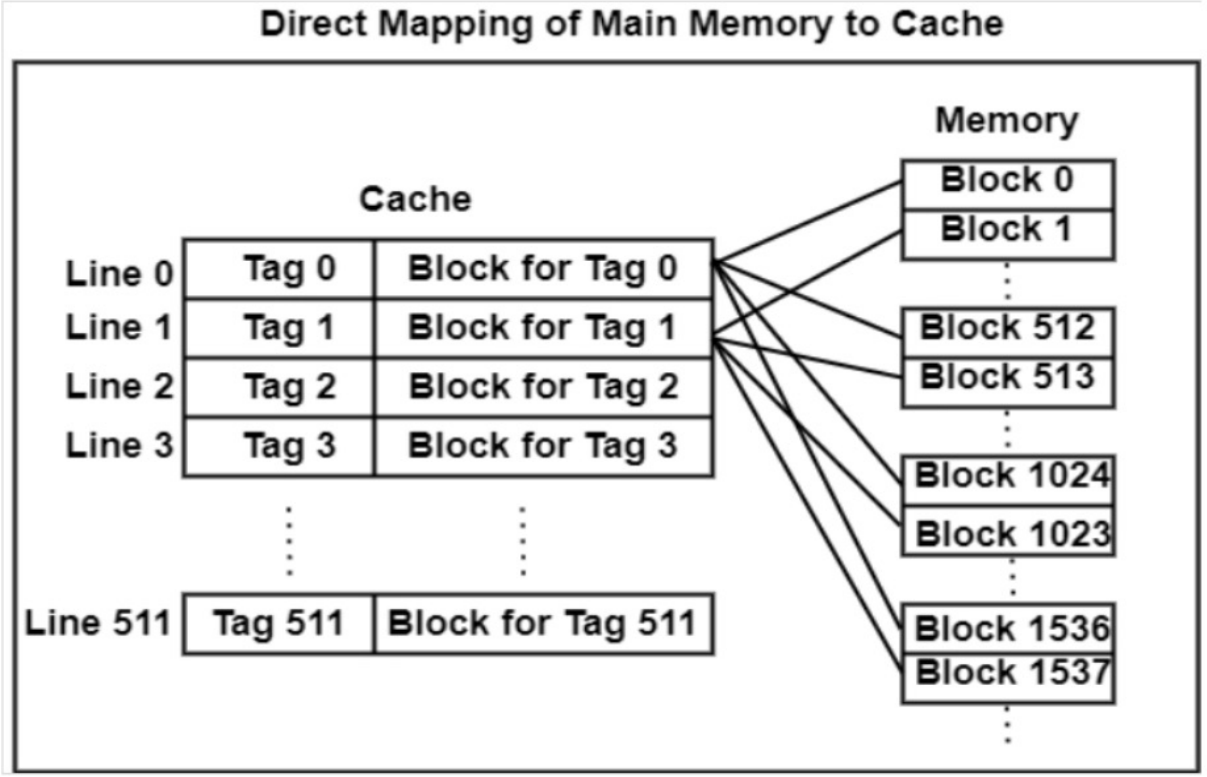

- Direct mapping is a procedure used to assign each memory block in the main memory to a particular line in the cache. If a line is already filled with a memory block and a new block needs to be loaded, then the old block is discarded from the cache.

1- Direct Mapping

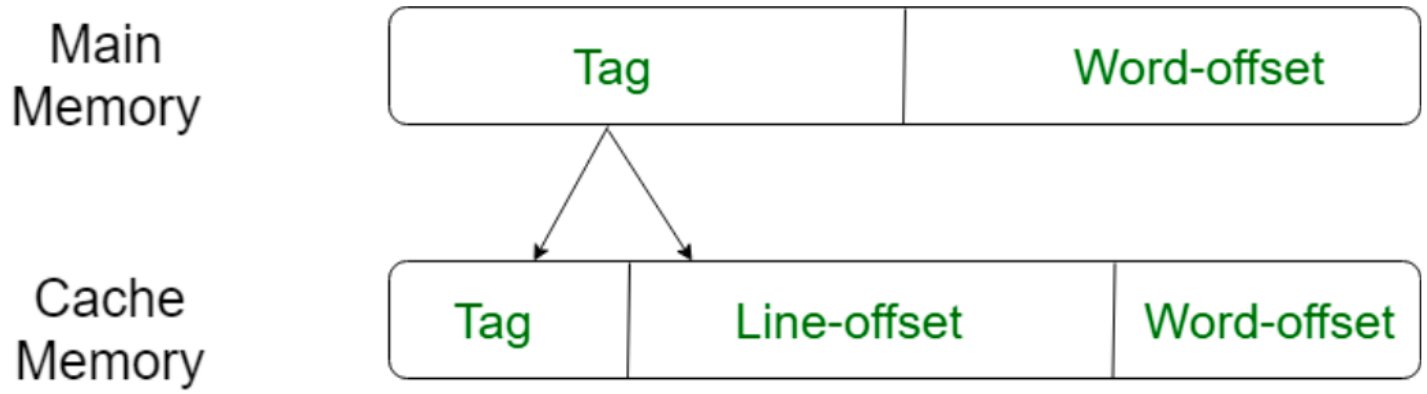

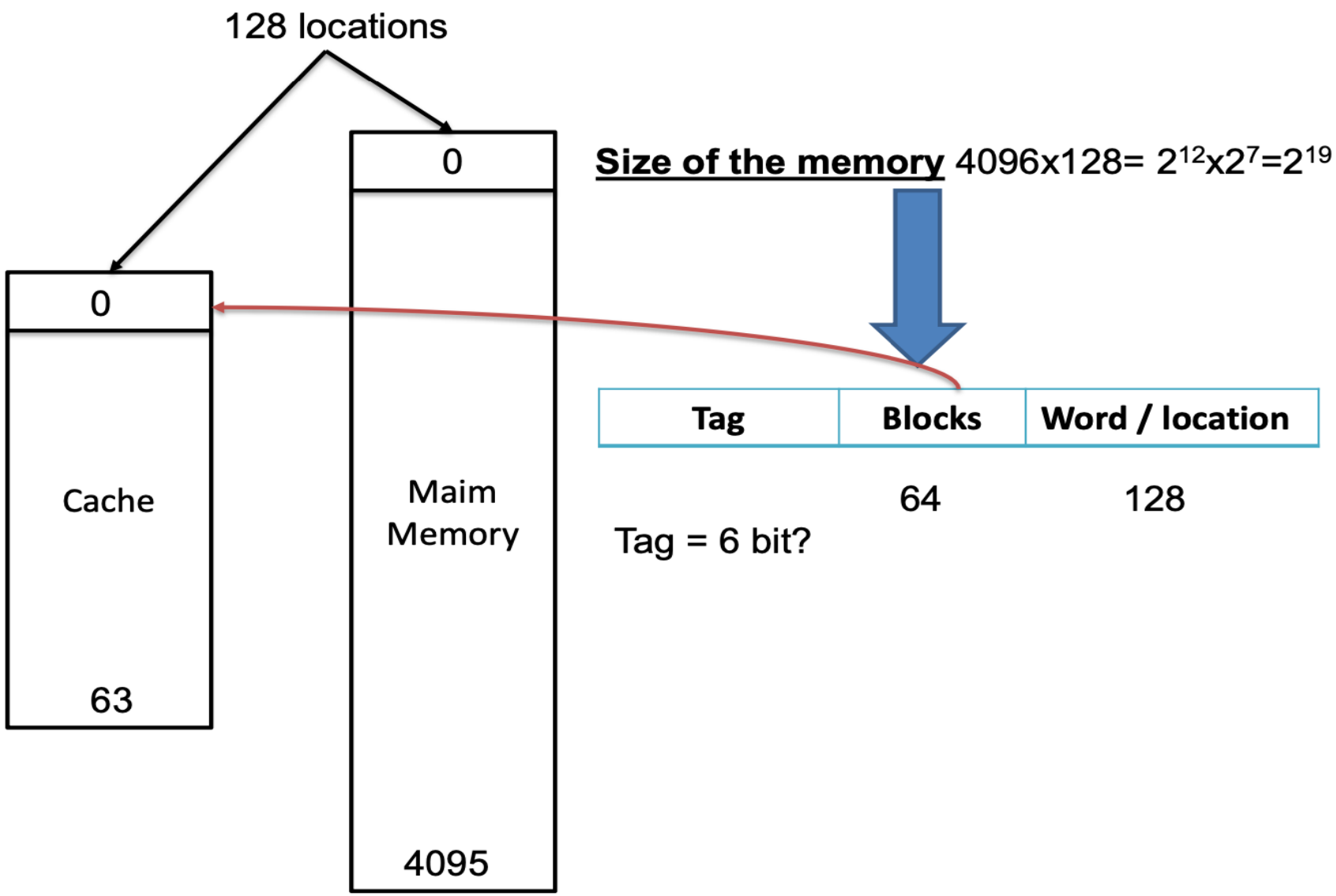

A direct cache mapping process used with 64 lines to access a memory with 4096 lines (pages) and each page / line contain 128 locations

1- Show the format of the main memory

2- Show the format of cache memory

3- How can the following blocks in the main memory maintained in the cache memory 0, 1, 2, 62, 63, 64, 65, 127, 128

128 locations
0
Cache
63
0
Maim
Memory
4095
Size of the memory 4096x128= 2^{12}x2^{7}=2^{19}
Tag
Blocks
Word / location
64
128
Tag = 6 bit?

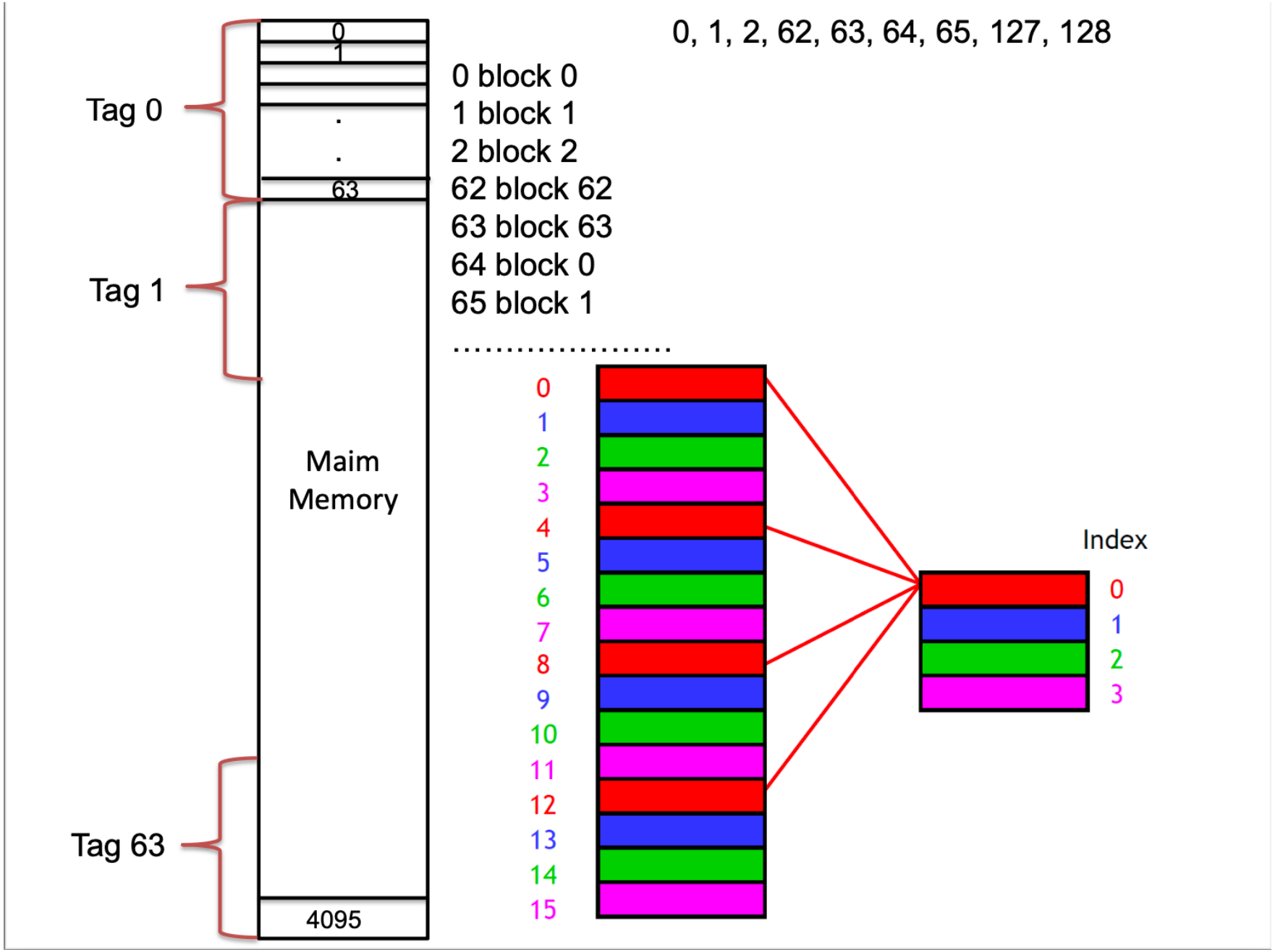
0, 1, 2, 62, 63, 64, 65, 127, 128
Tag 0
Tag 1
Tag 63
0
1
63
4095
Maim
Memory
0 block 0
1 block 1
2 block 2
62 block 62
63 block 63
64 block 0
65 block 1
0
1
2
3
4
5
6
7
8
9
10
11
12
13
14
15
Index
0
1
2
3

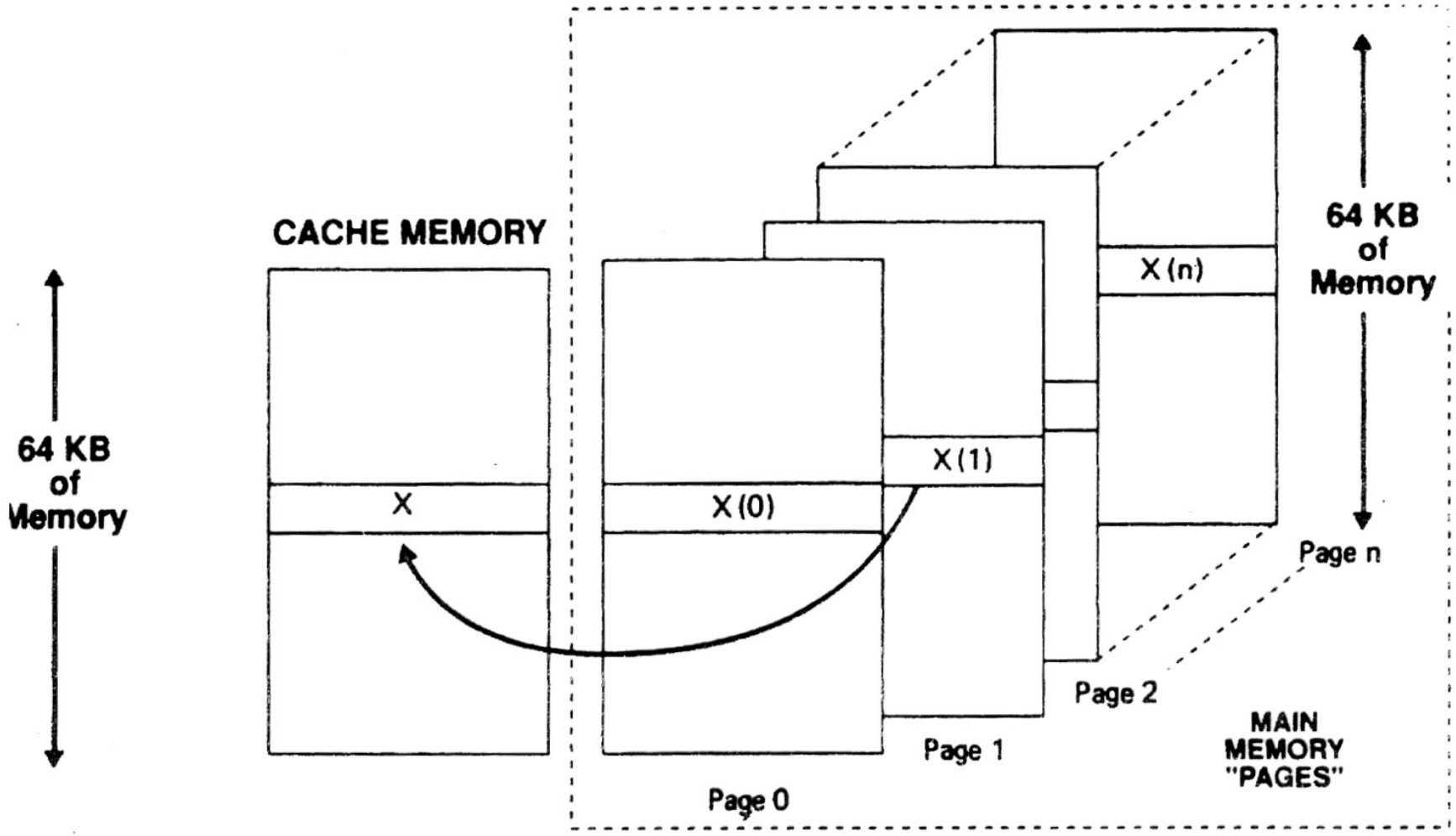

Figure 10.42 Organization of a direct-mapped memory subsystem. (Reprinted by permission of Intel Corp. Copyright/Intel Corp. 1990)

Address length: $s + w$ bits

Number of addressable units: 2^{s+w} words or bytes

Block size = line size = 2^{w} words or bytes

Number of blocks in main memory: $\frac{2^{s+w}}{2^{w}} = 2^{s}$

Number of lines in cache = $m = 2^{r}$

Size of cache: 2^{r+w} words or bytes

Size of tag: $s - r$ bits

2- Associative Mapping

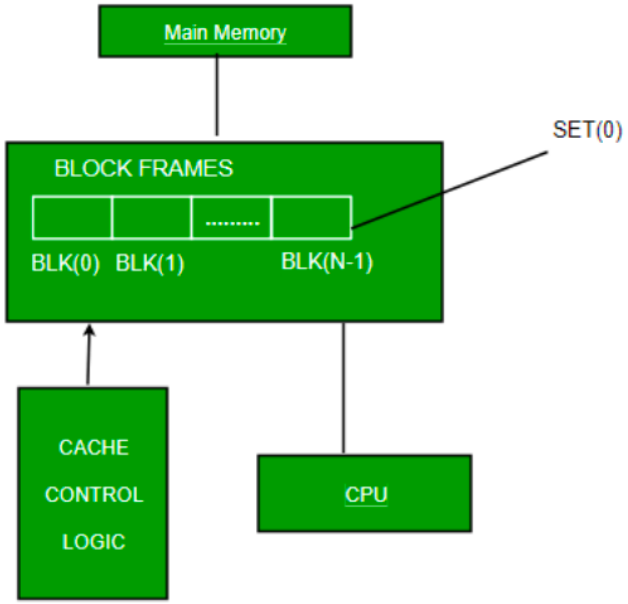

- In this type of mapping, the associative memory is used to store content and addresses of the memory word. Any block can go into any line of the cache. This means that the word id bits are used to identify which word in the block is needed, but the tag becomes all of the remaining bits. This enables the placement of any word at any place in the cache memory. It is considered to be the fastest and the most flexible mapping form.

2- Associative Mapping

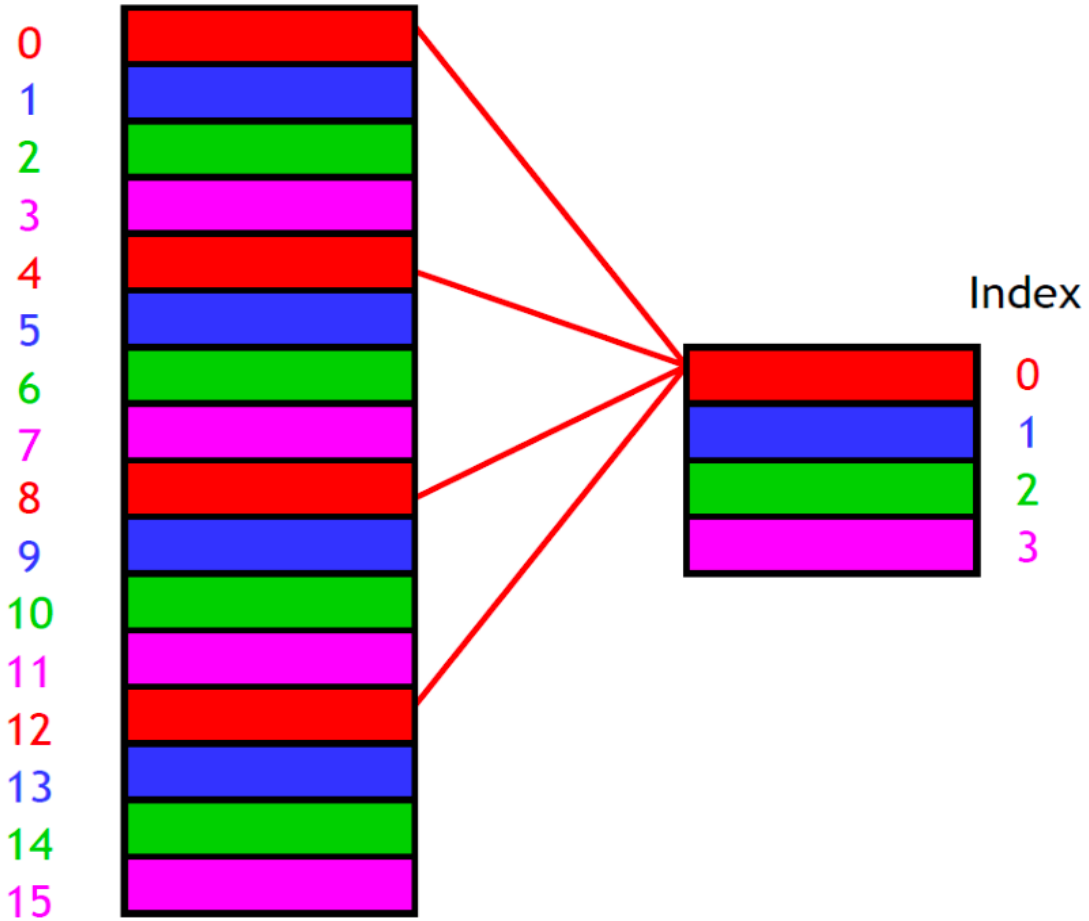

Remember:
Direct Mapping

2- Associative Mapping

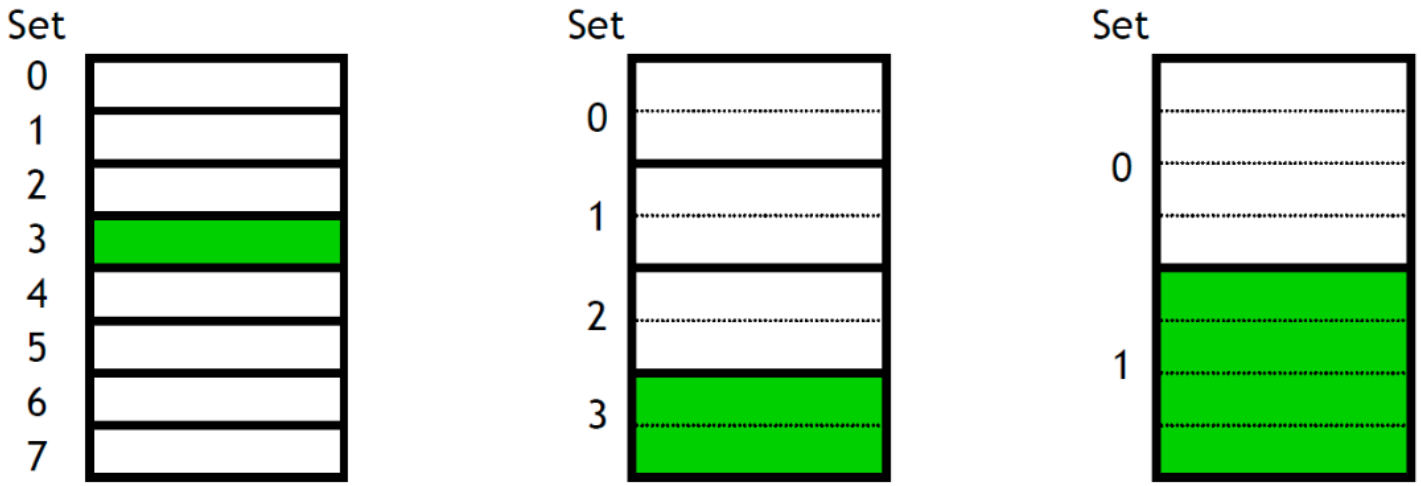

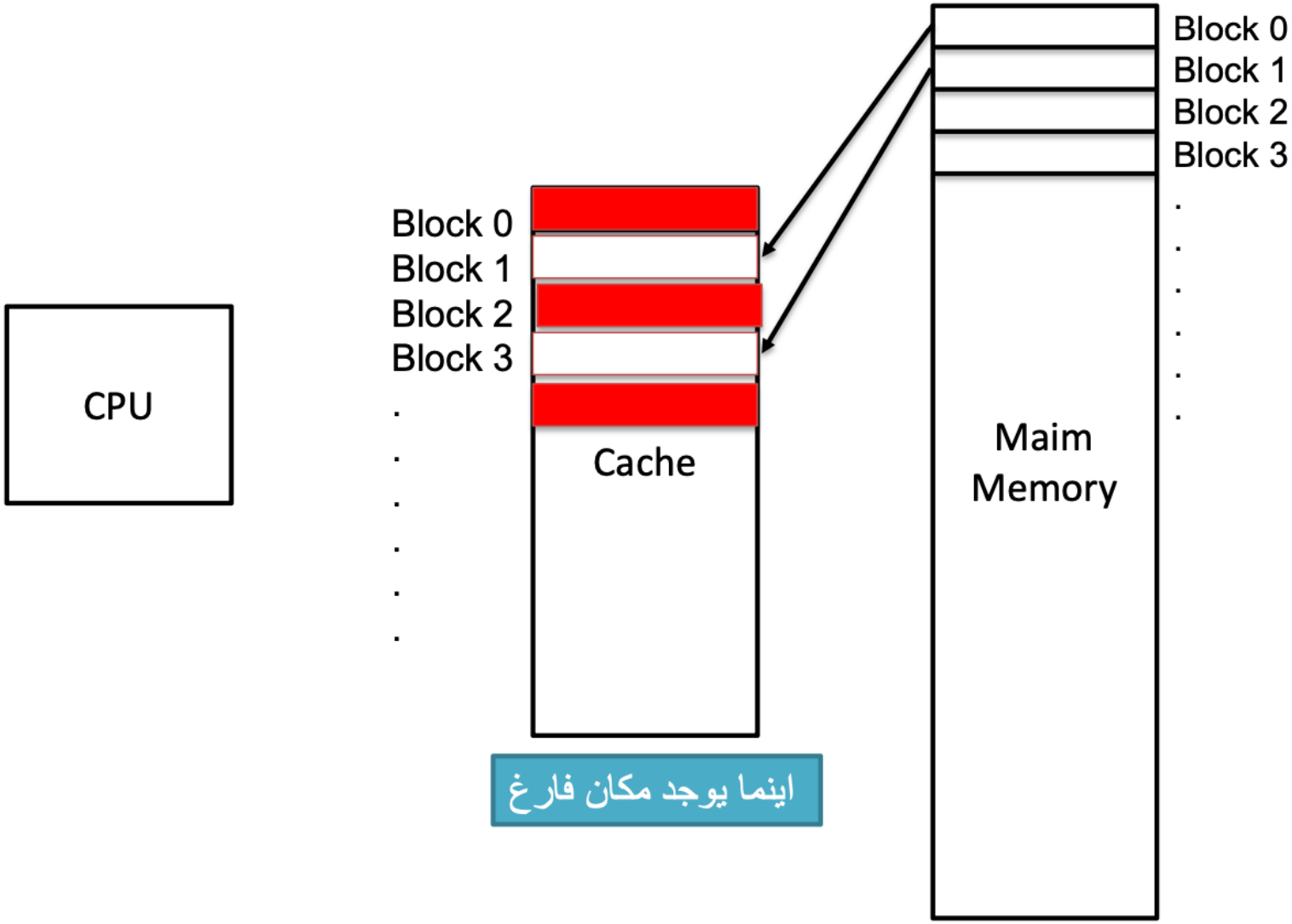
CPU
Block 0
Block 1
Block 2
Block 3
Cache
اينما يوجد مكان فارغ
Block 0
Block 1
Block 2
Block 3
Maim
Memory

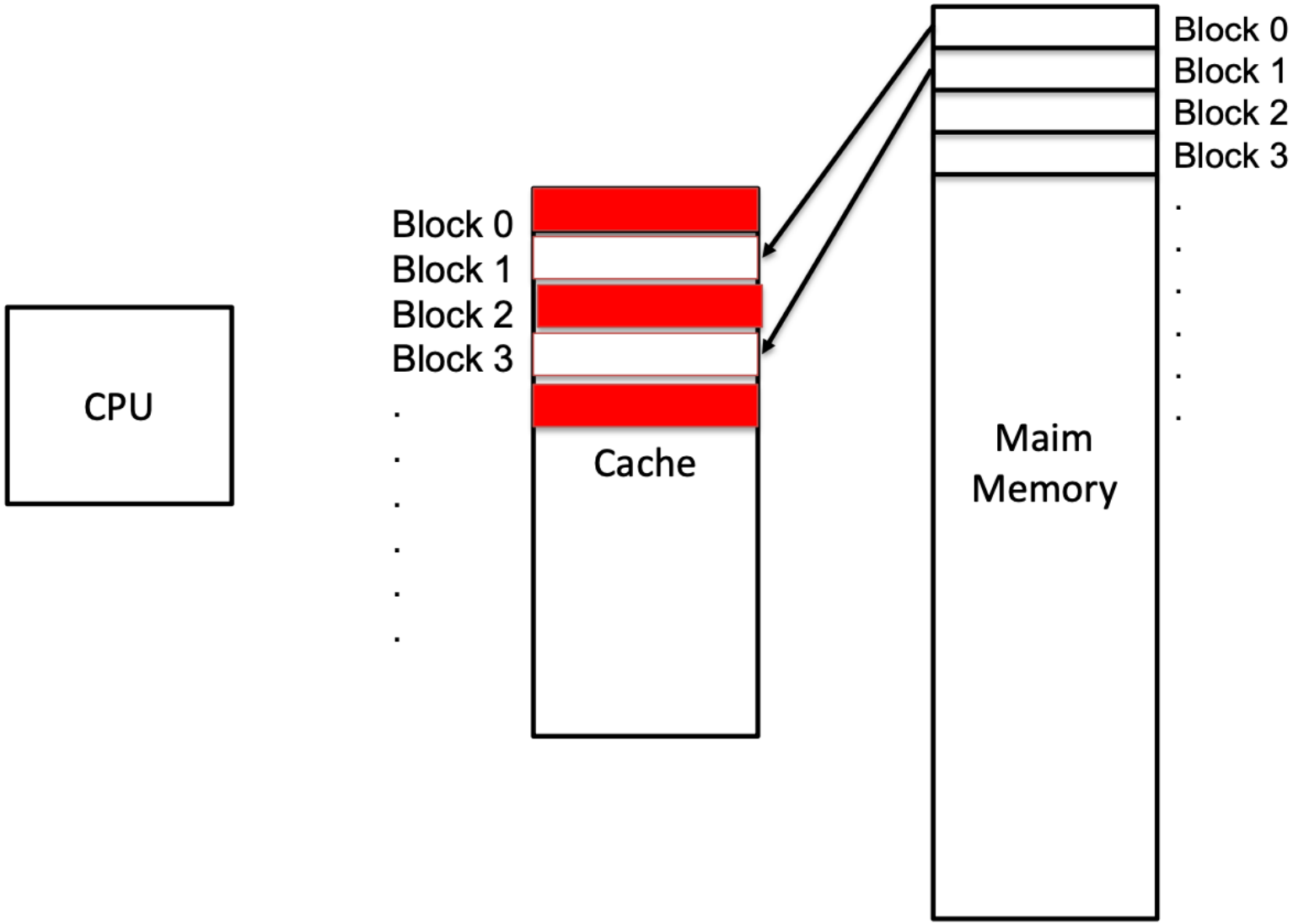

Tag	~~Blocks~~	Word / location

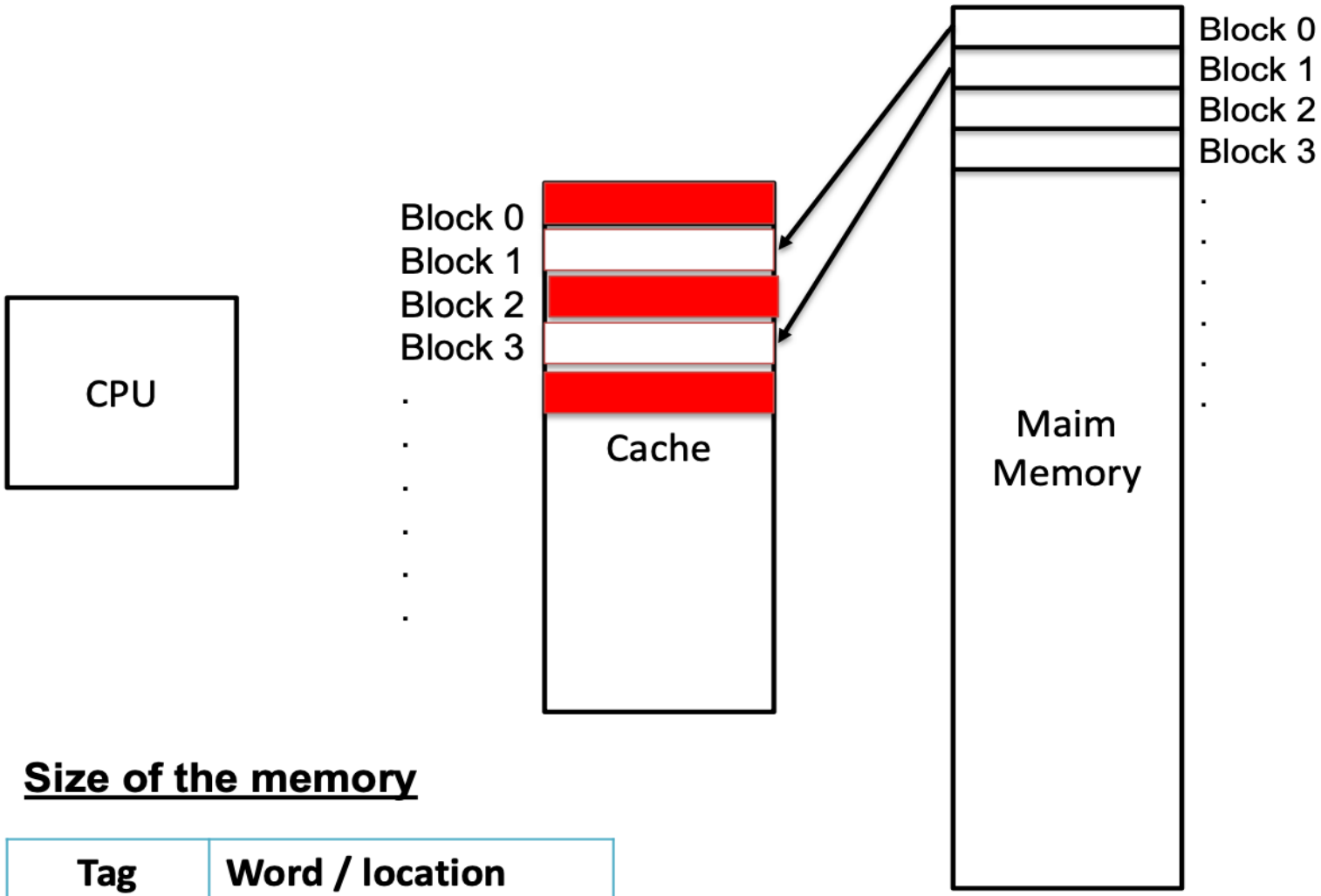

Size of the memory

Tag	Word / location

Tag = No. of Blocks in main memory

An associative cache mapping process used a memory 2^{16} and block size 8, cache memory 32 lines

1-

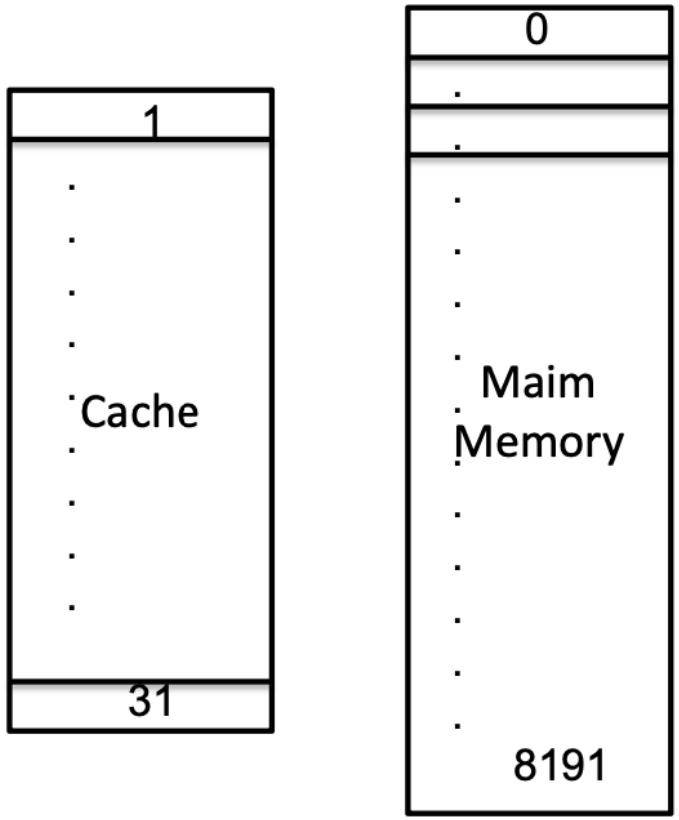

Show the format of the main memory

2- Find the block, tag and word for the address

0010 0000 0111 1011

[redacted]

<u>Size of the memory</u> $2^{16} = 2^{10} \times 2^{6} =$

1024×64

$= 64$ KB

$2^{16} / 2^{3} = 2^{13} = 2^{10} \times 2^{3} = 1024 \times 8$

$= 8192$ block size

Tag=Block= 13 bit

Word= 3 bit

13	**3**

0010 0000 0111 1011

2- fully associative

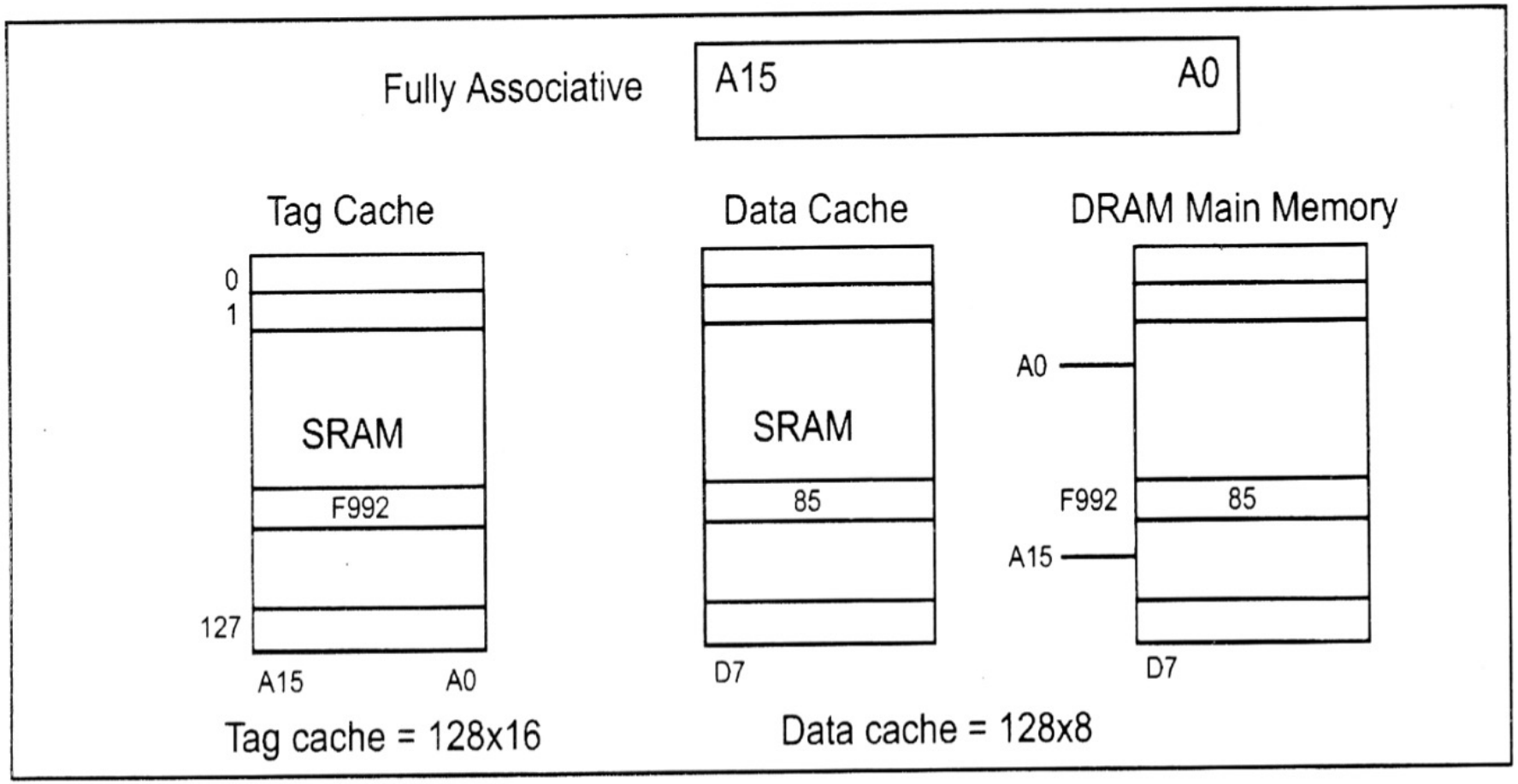

Figure 22-5. Fully Associative Cache

3- set associative

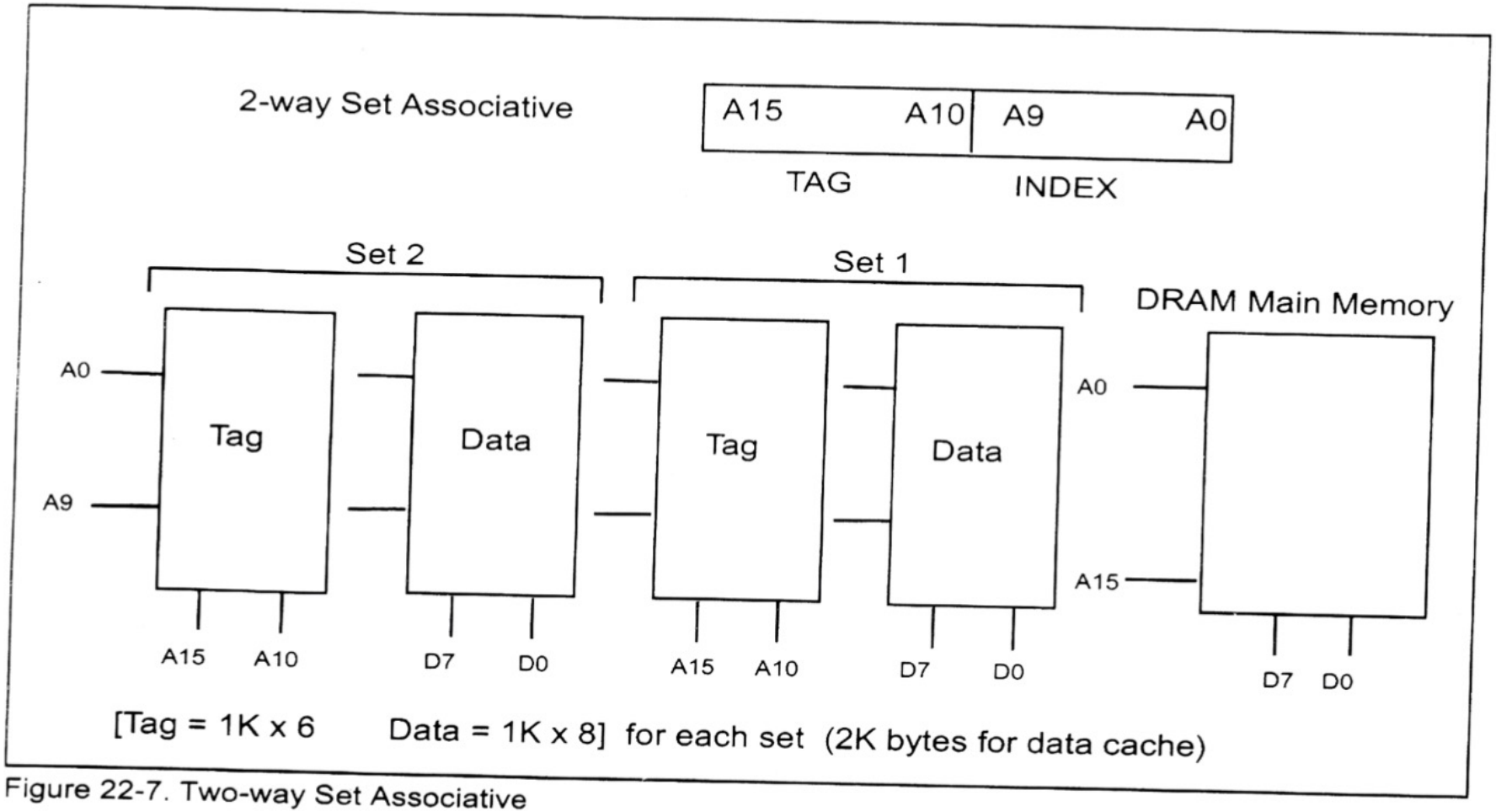

Figure 22-7. Two-way Set Associative

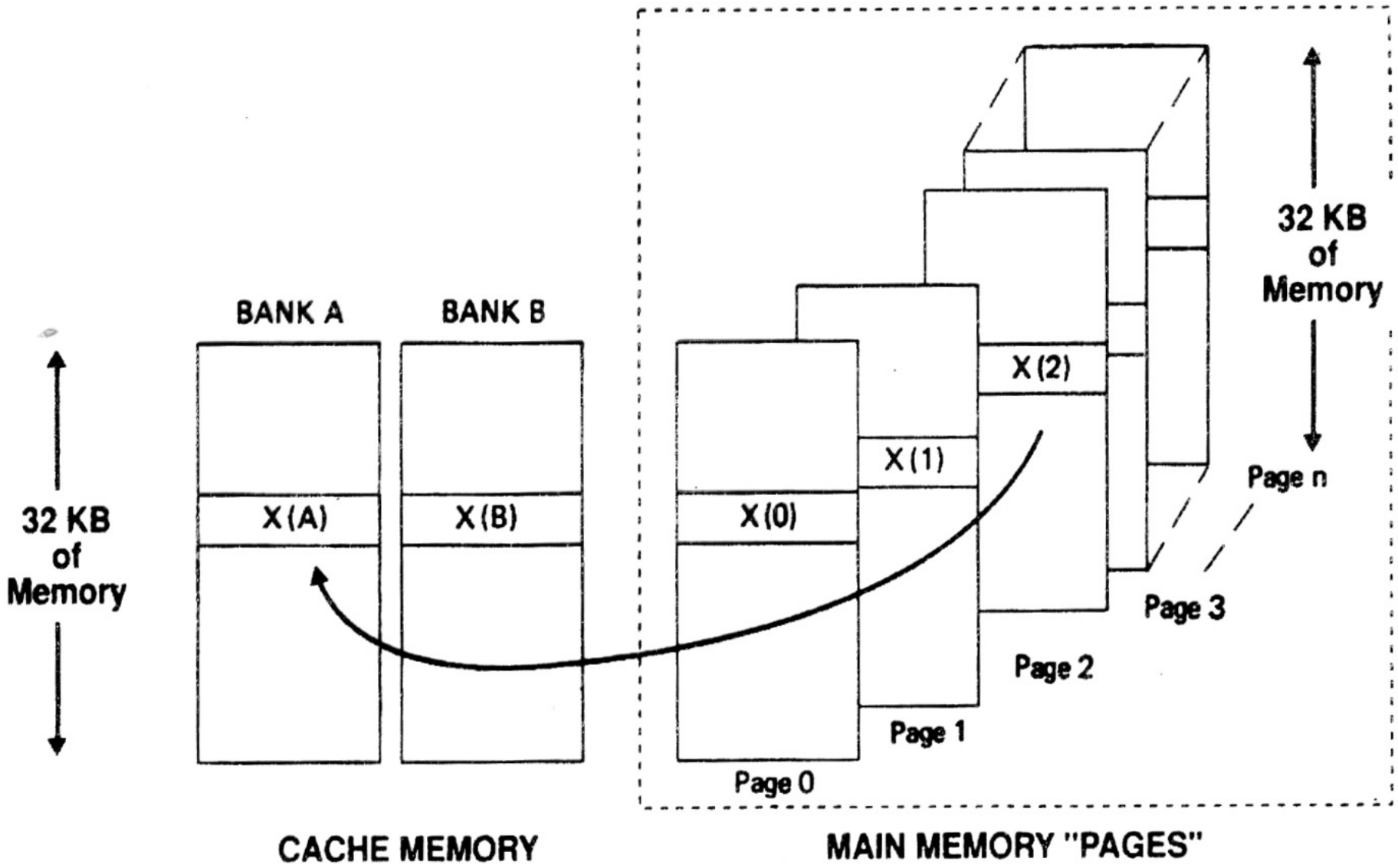

Figure 10.43 Organization of a two-way set associative memory subsystem. (Reprinted by permission of Intel Corp. Copyright/Intel Corp. 1990)

Example 22-14

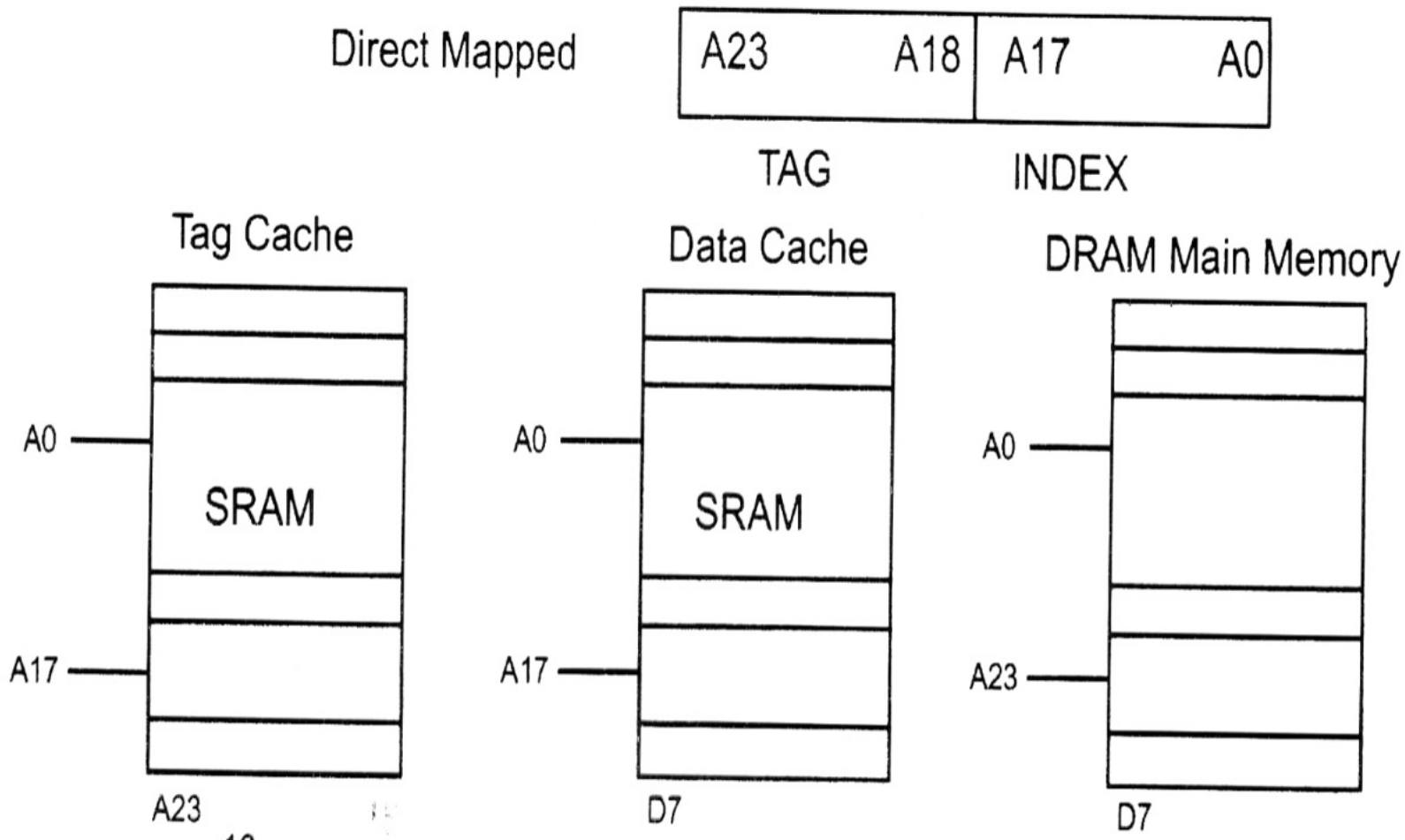

This example shows direct-mapped cache for 16M main memory.

Tag cache = $(2^{18} \times 6)/8$ = 192K bytes

Data cache = $(2^{18} \times 8)/8$ = 256K bytes

Example 22-15

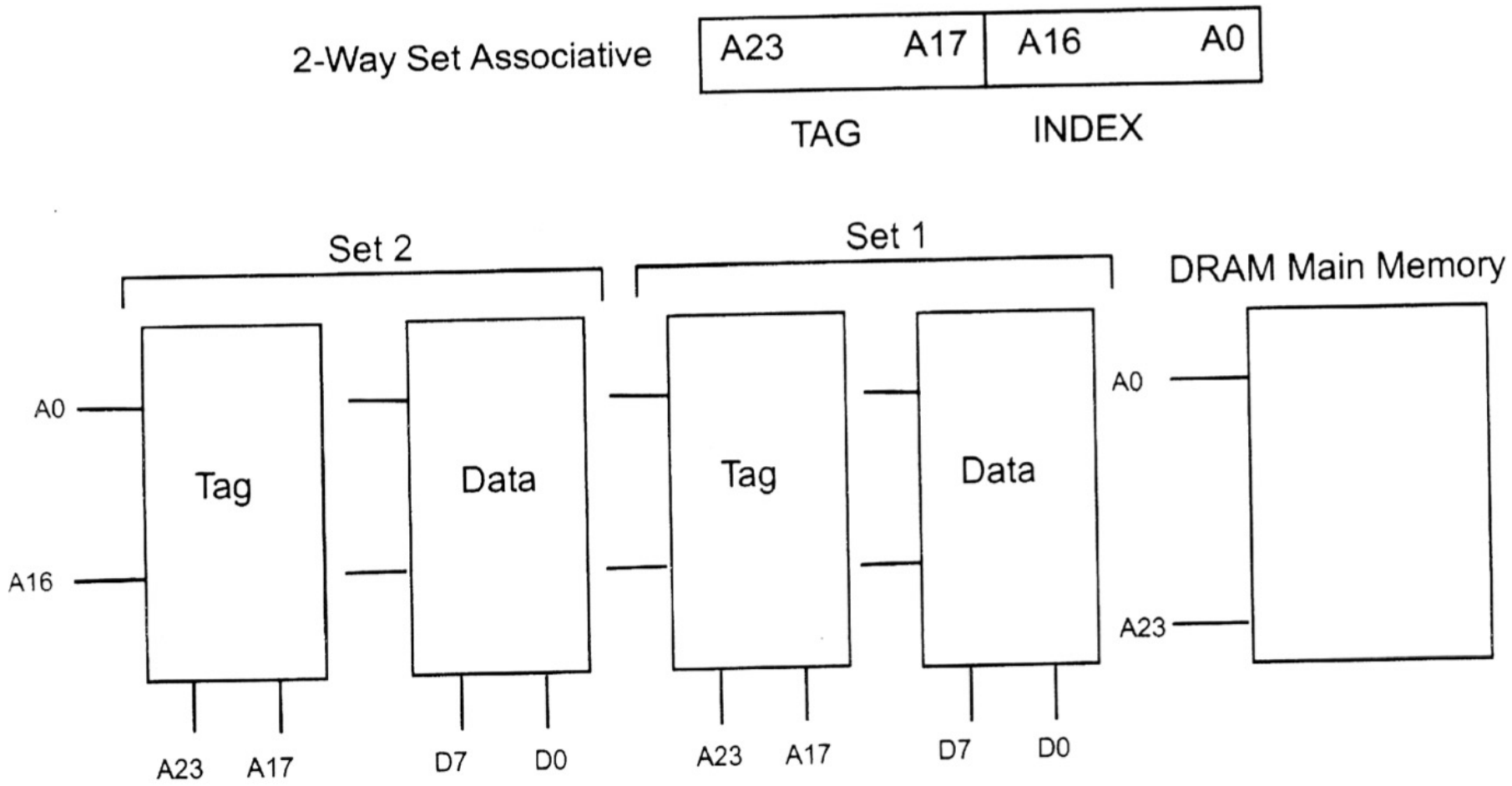

This example shows 2-way set associative cache for 16 MB main memory.

Tag = $2[(2^{17} \times 7)/8]$ = 224K bytes

Data = $2[(2^{17} \times 8)/8]$ = 256K bytes

Example 22-16

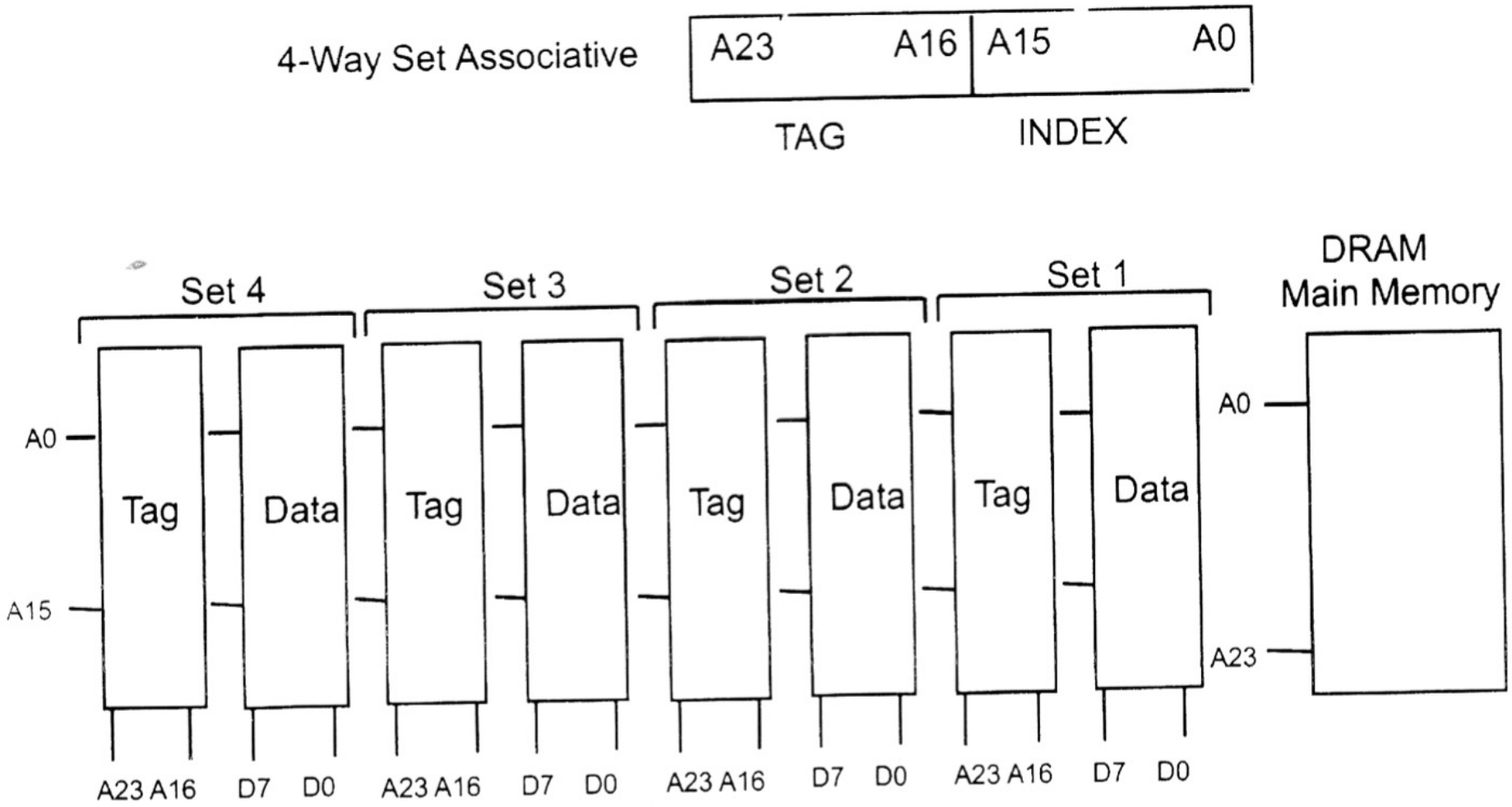

This example shows 4-way set associative cache for 16 MB main memory.

Tag = $4[(2^{16} \times 8)/8]$ = 256K bytes

Data = $4[(2^{16} \times 8)/8]$ = 256K bytes

40. Calculate the tag and data cache sizes needed for each of the following cases if the memory requesting address to main memory is 20 bits (A19 - A0). Assume a data bus of 8 bits. Draw a block diagram for each case.
(a) fully associative of 1024 depth
(b) direct mapped where A15 - A0 is for the index
(c) 2-way set associative where A14 - A0 is for the index
(d) 4-way set associative (e) 8-way set associative

41. In Problem 40, compare the size of data cache and tag cache parts (b), (c), (d), and (e). What is your conclusion?

42. Calculate the tag and data cache sizes needed for each of the following cases if the memory requesting address to main memory is 24 bits (A23 - A0). Assume a data bus of 8 bits. Draw a block diagram for each case.
(a) fully associative of 1024 depth
(b) direct mapped where A19 - A0 is for the index
(c) 2-way set associative where A18 - A0 is for the index
(d) 4-way set associative (e) 8-way set associative

43. In Problem 42, compare the size of data cache and tag cache for (b), (c), (d), and (e).What is your conclusion based on this comparison?