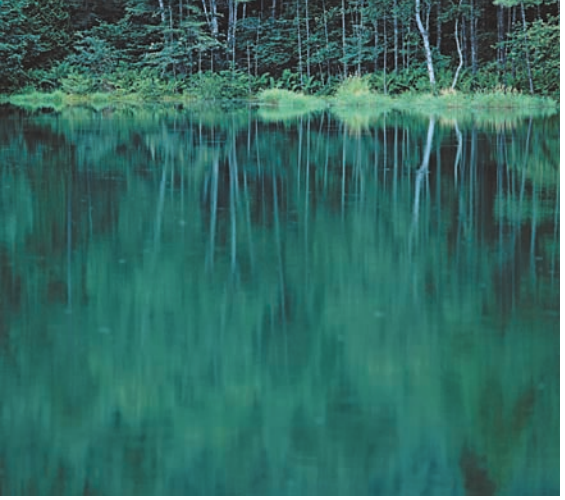

# 1 FUNCTIONS

**OVERVIEW** Functions are fundamental to the study of calculus. In this chapter we review what functions are and how they are pictured as graphs, how they are combined and transformed, and ways they can be classified. We review the trigonometric functions, and we discuss misrepresentations that can occur when using calculators and computers to obtain a function's graph. We also discuss inverse, exponential, and logarithmic functions. The real number system, Cartesian coordinates, straight lines, parabolas, and circles are reviewed in the Appendices.

## 1.1 Functions and Their Graphs

Functions are a tool for describing the real world in mathematical terms. A function can be represented by an equation, a graph, a numerical table, or a verbal description; we will use all four representations throughout this book. This section reviews these function ideas.

### Functions; Domain and Range

The temperature at which water boils depends on the elevation above sea level (the boiling point drops as you ascend). The interest paid on a cash investment depends on the length of time the investment is held. The area of a circle depends on the radius of the circle. The distance an object travels at constant speed along a straight-line path depends on the elapsed time.

In each case, the value of one variable quantity, say $y$, depends on the value of another variable quantity, which we might call $x$. We say that "$y$ is a function of $x$" and write this symbolically as

$$y = f(x) \qquad (\text{“}y \text{ equals } f \text{ of } x\text{”}).$$

In this notation, the symbol $f$ represents the function, the letter $x$ is the **independent variable** representing the input value of $f$, and $y$ is the **dependent variable** or output value of $f$ at $x$.

> **DEFINITION** A **function** $f$ from a set $D$ to a set $Y$ is a rule that assigns a *unique* (single) element $f(x) \in Y$ to each element $x \in D$.

The set $D$ of all possible input values is called the **domain** of the function. The set of all values of $f(x)$ as $x$ varies throughout $D$ is called the **range** of the function. The range may not include every element in the set $Y$. The domain and range of a function can be any sets of objects, but often in calculus they are sets of real numbers interpreted as points of a coordinate line. (In Chapters 13–16, we will encounter functions for which the elements of the sets are points in the coordinate plane or in space.)

Often a function is given by a formula that describes how to calculate the output value from the input variable. For instance, the equation $A = \pi r^2$ is a rule that calculates the area $A$ of a circle from its radius $r$ (so $r$, interpreted as a length, can only be positive in this formula). When we define a function $y = f(x)$ with a formula and the domain is not stated explicitly or restricted by context, the domain is assumed to be the largest set of real $x$-values for which the formula gives real $y$-values, the so-called **natural domain**. If we want to restrict the domain in some way, we must say so. The domain of $y = x^2$ is the entire set of real numbers. To restrict the domain of the function to, say, positive values of $x$, we would write "$y = x^2, x > 0$."

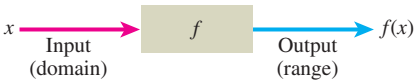


**FIGURE 1.1** A diagram showing a function as a kind of machine.

Changing the domain to which we apply a formula usually changes the range as well. The range of $y = x^2$ is $[0, \infty)$. The range of $y = x^2, x \geq 2$, is the set of all numbers obtained by squaring numbers greater than or equal to 2. In set notation (see Appendix 1), the range is $\{x^2 | x \geq 2\}$ or $\{y | y \geq 4\}$ or $[4, \infty)$.

When the range of a function is a set of real numbers, the function is said to be **real-valued**. The domains and ranges of many real-valued functions of a real variable are intervals or combinations of intervals. The intervals may be open, closed, or half open, and may be finite or infinite. The range of a function is not always easy to find.

A function $f$ is like a machine that produces an output value $f(x)$ in its range whenever we feed it an input value $x$ from its domain (Figure 1.1). The function keys on a calculator give an example of a function as a machine. For instance, the $\sqrt{x}$ key on a calculator gives an output value (the square root) whenever you enter a nonnegative number $x$ and press the $\sqrt{x}$ key.

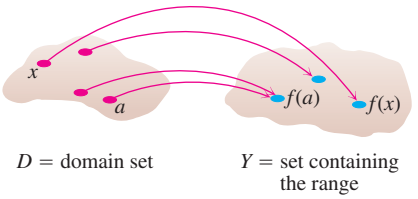


**FIGURE 1.2** A function from a set $D$ to a set $Y$ assigns a unique element of $Y$ to each element in $D$.

A function can also be pictured as an **arrow diagram** (Figure 1.2). Each arrow associates an element of the domain $D$ with a unique or single element in the set $Y$. In Figure 1.2, the arrows indicate that $f(a)$ is associated with $a$, $f(x)$ is associated with $x$, and so on. Notice that a function can have the same *value* at two different input elements in the domain (as occurs with $f(a)$ in Figure 1.2), but each input element $x$ is assigned a *single* output value $f(x)$.

**EXAMPLE 1** Let's verify the natural domains and associated ranges of some simple functions. The domains in each case are the values of $x$ for which the formula makes sense.

| Function | Domain ($x$) | Range ($y$) |
|---|---|---|
| $y = x^2$ | $(-\infty, \infty)$ | $[0, \infty)$ |
| $y = 1/x$ | $(-\infty, 0) \cup (0, \infty)$ | $(-\infty, 0) \cup (0, \infty)$ |
| $y = \sqrt{x}$ | $[0, \infty)$ | $[0, \infty)$ |
| $y = \sqrt{4 - x}$ | $(-\infty, 4]$ | $[0, \infty)$ |
| $y = \sqrt{1 - x^2}$ | $[-1, 1]$ | $[0, 1]$ |

**Solution** The formula $y = x^2$ gives a real $y$-value for any real number $x$, so the domain is $(-\infty, \infty)$. The range of $y = x^2$ is $[0, \infty)$ because the square of any real number is nonnegative and every nonnegative number $y$ is the square of its own square root, $y = \left(\sqrt{y}\right)^2$ for $y \geq 0$.

The formula $y = 1/x$ gives a real $y$-value for every $x$ except $x = 0$. For consistency in the rules of arithmetic, *we cannot divide any number by zero*. The range of $y = 1/x$, the set of reciprocals of all nonzero real numbers, is the set of all nonzero real numbers, since $y = 1/(1/y)$. That is, for $y \neq 0$ the number $x = 1/y$ is the input assigned to the output value $y$.

The formula $y = \sqrt{x}$ gives a real $y$-value only if $x \geq 0$. The range of $y = \sqrt{x}$ is $[0, \infty)$ because every nonnegative number is some number's square root (namely, it is the square root of its own square).

In $y = \sqrt{4 - x}$, the quantity $4 - x$ cannot be negative. That is, $4 - x \geq 0$, or $x \leq 4$. The formula gives real $y$-values for all $x \leq 4$. The range of $\sqrt{4 - x}$ is $[0, \infty)$, the set of all nonnegative numbers.

The formula $y = \sqrt{1 - x^2}$ gives a real $y$-value for every $x$ in the closed interval from $-1$ to 1. Outside this domain, $1 - x^2$ is negative and its square root is not a real number. The values of $1 - x^2$ vary from 0 to 1 on the given domain, and the square roots of these values do the same. The range of $\sqrt{1 - x^2}$ is $[0, 1]$. ■

## Graphs of Functions

If $f$ is a function with domain $D$, its **graph** consists of the points in the Cartesian plane whose coordinates are the input-output pairs for $f$. In set notation, the graph is

$$\{(x, f(x)) \mid x \in D\}.$$

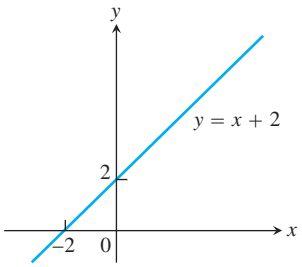

**FIGURE 1.3** The graph of $f(x) = x + 2$ is the set of points $(x, y)$ for which $y$ has the value $x + 2$.

The graph of the function $f(x) = x + 2$ is the set of points with coordinates $(x, y)$ for which $y = x + 2$. Its graph is the straight line sketched in Figure 1.3.

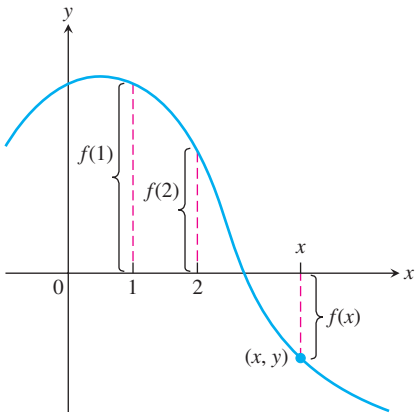

The graph of a function $f$ is a useful picture of its behavior. If $(x, y)$ is a point on the graph, then $y = f(x)$ is the height of the graph above the point $x$. The height may be positive or negative, depending on the sign of $f(x)$ (Figure 1.4).

**FIGURE 1.4** If $(x, y)$ lies on the graph of $f$, then the value $y = f(x)$ is the height of the graph above the point $x$ (or below $x$ if $f(x)$ is negative).

| $x$ | $y = x^2$ |
|---|---|
| $-2$ | 4 |
| $-1$ | 1 |
| 0 | 0 |
| 1 | 1 |
| $\frac{3}{2}$ | $\frac{9}{4}$ |
| 2 | 4 |

**EXAMPLE 2** Graph the function $y = x^2$ over the interval $[-2, 2]$.

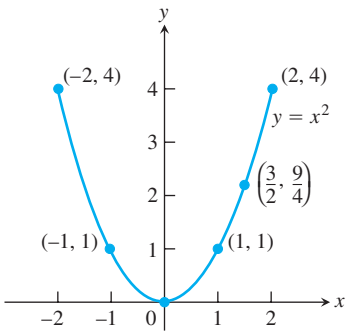

**FIGURE 1.5** Graph of the function in Example 2.

**Solution** Make a table of $xy$-pairs that satisfy the equation $y = x^2$. Plot the points $(x, y)$ whose coordinates appear in the table, and draw a *smooth* curve (labeled with its equation) through the plotted points (see Figure 1.5). ■

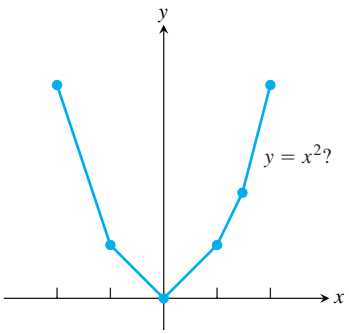

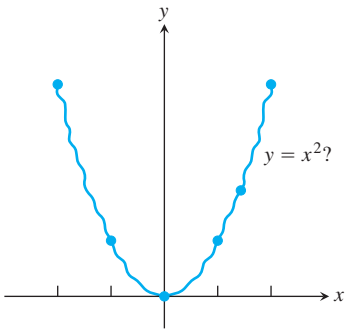

How do we know that the graph of $y = x^2$ doesn't look like one of these curves?

To find out, we could plot more points. But how would we then connect *them*? The basic question still remains: How do we know for sure what the graph looks like between the points we plot? Calculus answers this question, as we will see in Chapter 4. Meanwhile we will have to settle for plotting points and connecting them as best we can.

## Representing a Function Numerically

We have seen how a function may be represented algebraically by a formula (the area function) and visually by a graph (Example 2). Another way to represent a function is **numerically**, through a table of values. Numerical representations are often used by engineers and scientists. From an appropriate table of values, a graph of the function can be obtained using the method illustrated in Example 2, possibly with the aid of a computer. The graph consisting of only the points in the table is called a **scatterplot**.

**EXAMPLE 3**

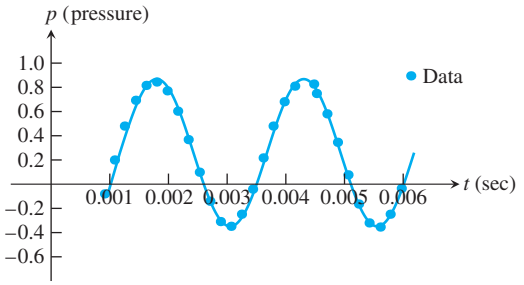

**FIGURE 1.6** A smooth curve through the plotted points gives a graph of the pressure function represented by Table 1.1 (Example 3).

Musical notes are pressure waves in the air. The data in Table 1.1 give recorded pressure displacement versus time in seconds of a musical note produced by a tuning fork. The table provides a representation of the pressure function over time. If we first make a scatterplot and then connect approximately the data points $(t, p)$ from the table, we obtain the graph shown in Figure 1.6.

**TABLE 1.1** Tuning fork data

| Time | Pressure | Time | Pressure |
|---|---|---|---|
| 0.00091 | −0.080 | 0.00362 | 0.217 |
| 0.00108 | 0.200 | 0.00379 | 0.480 |
| 0.00125 | 0.480 | 0.00398 | 0.681 |
| 0.00144 | 0.693 | 0.00416 | 0.810 |
| 0.00162 | 0.816 | 0.00435 | 0.827 |
| 0.00180 | 0.844 | 0.00453 | 0.749 |
| 0.00198 | 0.771 | 0.00471 | 0.581 |
| 0.00216 | 0.603 | 0.00489 | 0.346 |
| 0.00234 | 0.368 | 0.00507 | 0.077 |
| 0.00253 | 0.099 | 0.00525 | −0.164 |
| 0.00271 | −0.141 | 0.00543 | −0.320 |
| 0.00289 | −0.309 | 0.00562 | −0.354 |
| 0.00307 | −0.348 | 0.00579 | −0.248 |
| 0.00325 | −0.248 | 0.00598 | −0.035 |
| 0.00344 | −0.041 | | |

## The Vertical Line Test for a Function

Not every curve in the coordinate plane can be the graph of a function. A function $f$ can have only one value $f(x)$ for each $x$ in its domain, so *no vertical* line can intersect the graph of a function more than once. If $a$ is in the domain of the function $f$, then the vertical line $x = a$ will intersect the graph of $f$ at the single point $(a, f(a))$.

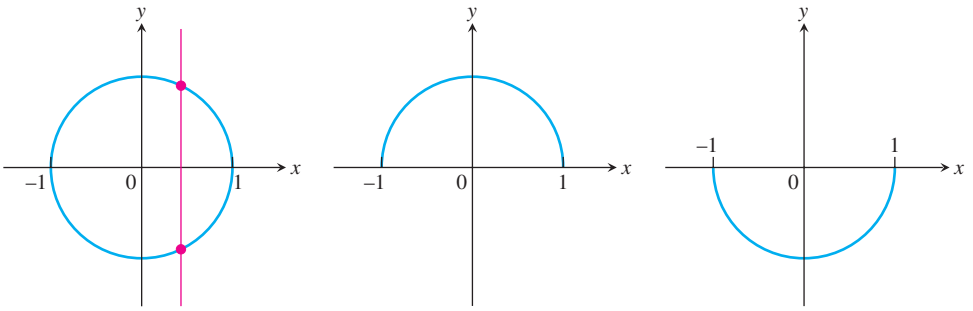

A circle cannot be the graph of a function since some vertical lines intersect the circle twice. The circle in Figure 1.7a, however, does contain the graphs of *two* functions of $x$: the upper semicircle defined by the function $f(x) = \sqrt{1 - x^2}$ and the lower semicircle defined by the function $g(x) = -\sqrt{1 - x^2}$ (Figures 1.7b and 1.7c).

**FIGURE 1.7** (a) The circle is not the graph of a function; it fails the vertical line test. (b) The upper semicircle is the graph of a function $f(x) = \sqrt{1 - x^2}$. (c) The lower semicircle is the graph of a function $g(x) = -\sqrt{1 - x^2}$.

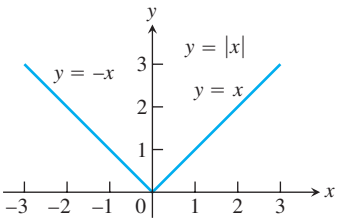


**FIGURE 1.8** The absolute value function has domain $(-\infty, \infty)$ and range $[0, \infty)$.

## Piecewise-Defined Functions

Sometimes a function is described by using different formulas on different parts of its domain. One example is the **absolute value function**

$$|x| = \begin{cases} x, & x \geq 0 \\ -x, & x < 0, \end{cases}$$

whose graph is given in Figure 1.8. The right-hand side of the equation means that the function equals $x$ if $x \geq 0$, and equals $-x$ if $x < 0$. Here are some other examples.

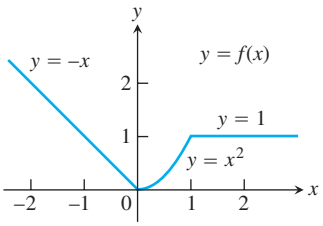


**FIGURE 1.9** To graph the function $y = f(x)$ shown here, we apply different formulas to different parts of its domain (Example 4).

**EXAMPLE 4** The function

$$f(x) = \begin{cases} -x, & x < 0 \\ x^2, & 0 \leq x \leq 1 \\ 1, & x > 1 \end{cases}$$

is defined on the entire real line but has values given by different formulas depending on the position of $x$. The values of $f$ are given by $y = -x$ when $x < 0$, $y = x^2$ when $0 \leq x \leq 1$, and $y = 1$ when $x > 1$. The function, however, is *just one function* whose domain is the entire set of real numbers (Figure 1.9). ■

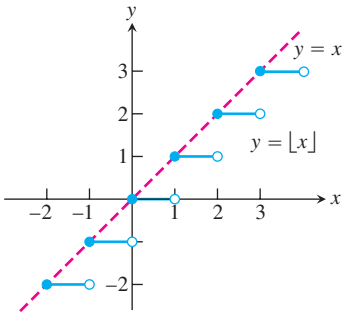


**FIGURE 1.10** The graph of the greatest integer function $y = \lfloor x \rfloor$ lies on or below the line $y = x$, so it provides an integer floor for $x$ (Example 5).

**EXAMPLE 5** The function whose value at any number $x$ is the *greatest integer less than or equal to* $x$ is called the **greatest integer function** or the **integer floor function**. It is denoted $\lfloor x \rfloor$. Figure 1.10 shows the graph. Observe that

$$\lfloor 2.4 \rfloor = 2, \quad \lfloor 1.9 \rfloor = 1, \quad \lfloor 0 \rfloor = 0, \quad \lfloor -1.2 \rfloor = -2,$$
$$\lfloor 2 \rfloor = 2, \quad \lfloor 0.2 \rfloor = 0, \quad \lfloor -0.3 \rfloor = -1 \quad \lfloor -2 \rfloor = -2.$$ ■

**EXAMPLE 6** The function whose value at any number $x$ is the *smallest integer greater than or equal to* $x$ is called the **least integer function** or the **integer ceiling function**. It is denoted $\lceil x \rceil$. Figure 1.11 shows the graph. For positive values of $x$, this function might represent, for example, the cost of parking $x$ hours in a parking lot which charges \$1 for each hour or part of an hour. ■

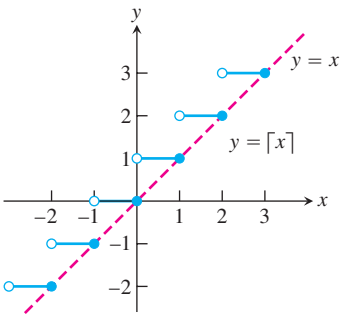


**FIGURE 1.11** The graph of the least integer function $y = \lceil x \rceil$ lies on or above the line $y = x$, so it provides an integer ceiling for $x$ (Example 6).

## Increasing and Decreasing Functions

If the graph of a function *climbs* or *rises* as you move from left to right, we say that the function is *increasing*. If the graph *descends* or *falls* as you move from left to right, the function is *decreasing*.

> **DEFINITIONS** Let $f$ be a function defined on an interval $I$ and let $x_1$ and $x_2$ be any two points in $I$.
>
> 1. If $f(x_2) > f(x_1)$ whenever $x_1 < x_2$, then $f$ is said to be **increasing** on $I$.
> 2. If $f(x_2) < f(x_1)$ whenever $x_1 < x_2$, then $f$ is said to be **decreasing** on $I$.

It is important to realize that the definitions of increasing and decreasing functions must be satisfied for *every* pair of points $x_1$ and $x_2$ in $I$ with $x_1 < x_2$. Because we use the inequality $<$ to compare the function values, instead of $\leq$, it is sometimes said that $f$ is *strictly* increasing or decreasing on $I$. The interval $I$ may be finite (also called bounded) or infinite (unbounded) and by definition never consists of a single point (Appendix 1).

**EXAMPLE 7** The function graphed in Figure 1.9 is decreasing on $(-\infty, 0]$ and increasing on $[0, 1]$. The function is neither increasing nor decreasing on the interval $[1, \infty)$ because of the strict inequalities used to compare the function values in the definitions. ■

## Even Functions and Odd Functions: Symmetry

The graphs of *even* and *odd* functions have characteristic symmetry properties.

> **DEFINITIONS** A function $y = f(x)$ is an
>
> **even function of $x$** if $f(-x) = f(x)$,
> **odd function of $x$** if $f(-x) = -f(x)$,
>
> for every $x$ in the function's domain.

The names *even* and *odd* come from powers of $x$. If $y$ is an even power of $x$, as in $y = x^2$ or $y = x^4$, it is an even function of $x$ because $(-x)^2 = x^2$ and $(-x)^4 = x^4$. If $y$ is an odd power of $x$, as in $y = x$ or $y = x^3$, it is an odd function of $x$ because $(-x)^1 = -x$ and $(-x)^3 = -x^3$.

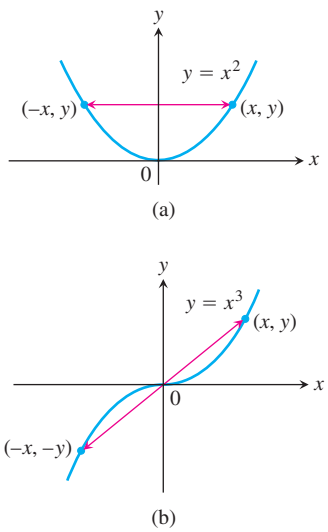

The graph of an even function is **symmetric about the $y$-axis**. Since $f(-x) = f(x)$, a point $(x, y)$ lies on the graph if and only if the point $(-x, y)$ lies on the graph (Figure 1.12a). A reflection across the $y$-axis leaves the graph unchanged.

The graph of an odd function is **symmetric about the origin**. Since $f(-x) = -f(x)$, a point $(x, y)$ lies on the graph if and only if the point $(-x, -y)$ lies on the graph (Figure 1.12b). Equivalently, a graph is symmetric about the origin if a rotation of 180° about the origin leaves the graph unchanged. Notice that the definitions imply that both $x$ and $-x$ must be in the domain of $f$.

**FIGURE 1.12** (a) The graph of $y = x^2$ (an even function) is symmetric about the $y$-axis. (b) The graph of $y = x^3$ (an odd function) is symmetric about the origin.

**EXAMPLE 8**

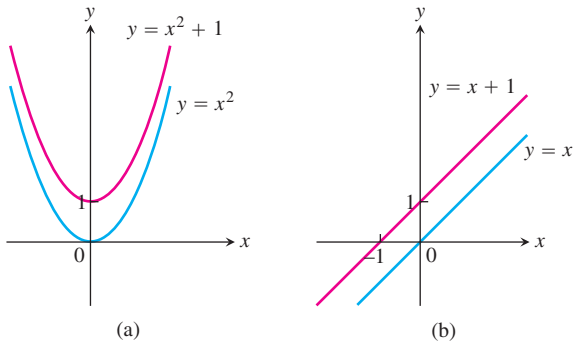

| | |
|---|---|
| $f(x) = x^2$ | Even function: $(-x)^2 = x^2$ for all $x$; symmetry about $y$-axis. |
| $f(x) = x^2 + 1$ | Even function: $(-x)^2 + 1 = x^2 + 1$ for all $x$; symmetry about $y$-axis (Figure 1.13a). |
| $f(x) = x$ | Odd function: $(-x) = -x$ for all $x$; symmetry about the origin. |
| $f(x) = x + 1$ | Not odd: $f(-x) = -x + 1$, but $-f(x) = -x - 1$. The two are not equal.<br>Not even: $(-x) + 1 \neq x + 1$ for all $x \neq 0$ (Figure 1.13b). ■ |

**FIGURE 1.13** (a) When we add the constant term 1 to the function $y = x^2$, the resulting function $y = x^2 + 1$ is still even and its graph is still symmetric about the $y$-axis. (b) When we add the constant term 1 to the function $y = x$, the resulting function $y = x + 1$ is no longer odd. The symmetry about the origin is lost (Example 8).

## Common Functions

A variety of important types of functions are frequently encountered in calculus. We identify and briefly describe them here.

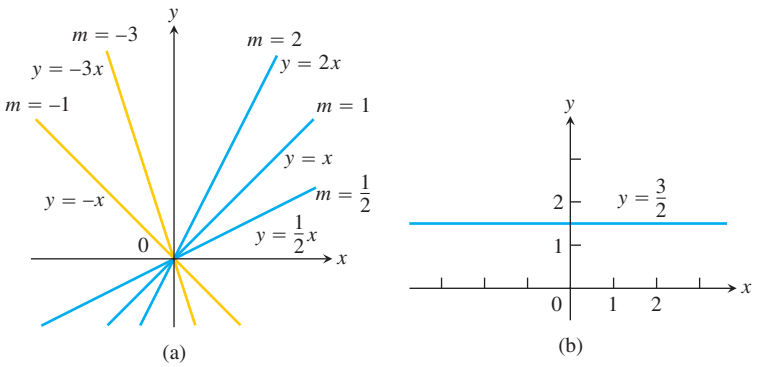

**FIGURE 1.14** (a) Lines through the origin with slope $m$. (b) A constant function with slope $m = 0$.

**Linear Functions** A function of the form $f(x) = mx + b$, for constants $m$ and $b$, is called a **linear function**. Figure 1.14a shows an array of lines $f(x) = mx$ where $b = 0$, so these lines pass through the origin. The function $f(x) = x$ where $m = 1$ and $b = 0$ is called the **identity function**. Constant functions result when the slope $m = 0$ (Figure 1.14b). A linear function with positive slope whose graph passes through the origin is called a *proportionality* relationship.

> **DEFINITION** Two variables $y$ and $x$ are **proportional** (to one another) if one is always a constant multiple of the other; that is, if $y = kx$ for some nonzero constant $k$.

If the variable $y$ is proportional to the reciprocal $1/x$, then sometimes it is said that $y$ is **inversely proportional** to $x$ (because $1/x$ is the multiplicative inverse of $x$).

**Power Functions** A function $f(x) = x^a$, where $a$ is a constant, is called a **power function**. There are several important cases to consider.

**(a)** $a = n$, a positive integer.

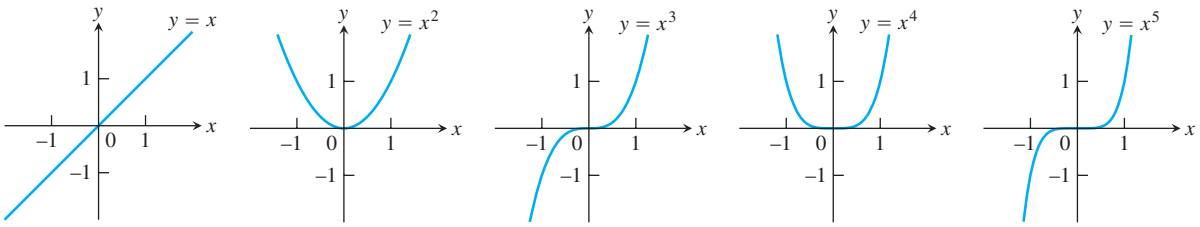

**FIGURE 1.15** Graphs of $f(x) = x^n$, $n = 1, 2, 3, 4, 5$, defined for $-\infty < x < \infty$.

The graphs of $f(x) = x^n$, for $n = 1, 2, 3, 4, 5$, are displayed in Figure 1.15. These functions are defined for all real values of $x$. Notice that as the power $n$ gets larger, the curves tend to flatten toward the $x$-axis on the interval $(-1, 1)$, and also rise more steeply for $|x| > 1$. Each curve passes through the point $(1, 1)$ and through the origin. The graphs of functions with even powers are symmetric about the $y$-axis; those with odd powers are symmetric about the origin. The even-powered functions are decreasing on the interval $(-\infty, 0]$ and increasing on $[0, \infty)$; the odd-powered functions are increasing over the entire real line $(-\infty, \infty)$.

**(b)** $a = -1$ or $a = -2$.

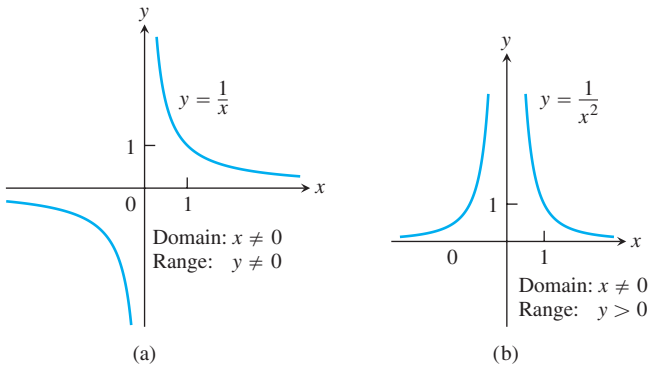

**FIGURE 1.16** Graphs of the power functions $f(x) = x^a$ for part (a) $a = -1$ and for part (b) $a = -2$.

The graphs of the functions $f(x) = x^{-1} = 1/x$ and $g(x) = x^{-2} = 1/x^2$ are shown in Figure 1.16. Both functions are defined for all $x \neq 0$ (you can never divide by zero). The graph of $y = 1/x$ is the hyperbola $xy = 1$, which approaches the coordinate axes far from the origin. The graph of $y = 1/x^2$ also approaches the coordinate axes. The graph of the function $f$ is symmetric about the origin; $f$ is decreasing on the intervals $(-\infty, 0)$ and $(0, \infty)$. The graph of the function $g$ is symmetric about the $y$-axis; $g$ is increasing on $(-\infty, 0)$ and decreasing on $(0, \infty)$.

**(c)**

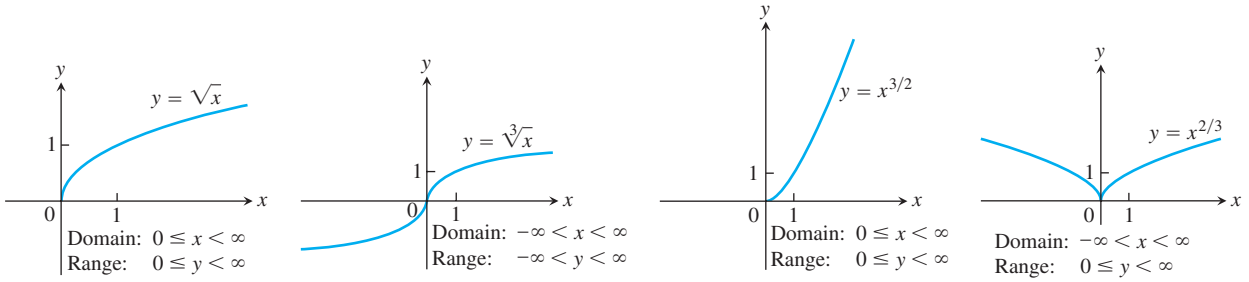

**FIGURE 1.17** Graphs of the power functions $f(x) = x^a$ for $a = \frac{1}{2}, \frac{1}{3}, \frac{3}{2}$, and $\frac{2}{3}$.

$a = \frac{1}{2}, \frac{1}{3}, \frac{3}{2}$, and $\frac{2}{3}$.

The functions $f(x) = x^{1/2} = \sqrt{x}$ and $g(x) = x^{1/3} = \sqrt[3]{x}$ are the **square root** and **cube root** functions, respectively. The domain of the square root function is $[0, \infty)$, but the cube root function is defined for all real $x$. Their graphs are displayed in Figure 1.17 along with the graphs of $y = x^{3/2}$ and $y = x^{2/3}$. (Recall that $x^{3/2} = (x^{1/2})^3$ and $x^{2/3} = (x^{1/3})^2$.)

**Polynomials** A function $p$ is a **polynomial** if

$$p(x) = a_n x^n + a_{n-1}x^{n-1} + \cdots + a_1 x + a_0$$

where $n$ is a nonnegative integer and the numbers $a_0, a_1, a_2, \ldots, a_n$ are real constants (called the **coefficients** of the polynomial). All polynomials have domain $(-\infty, \infty)$. If the

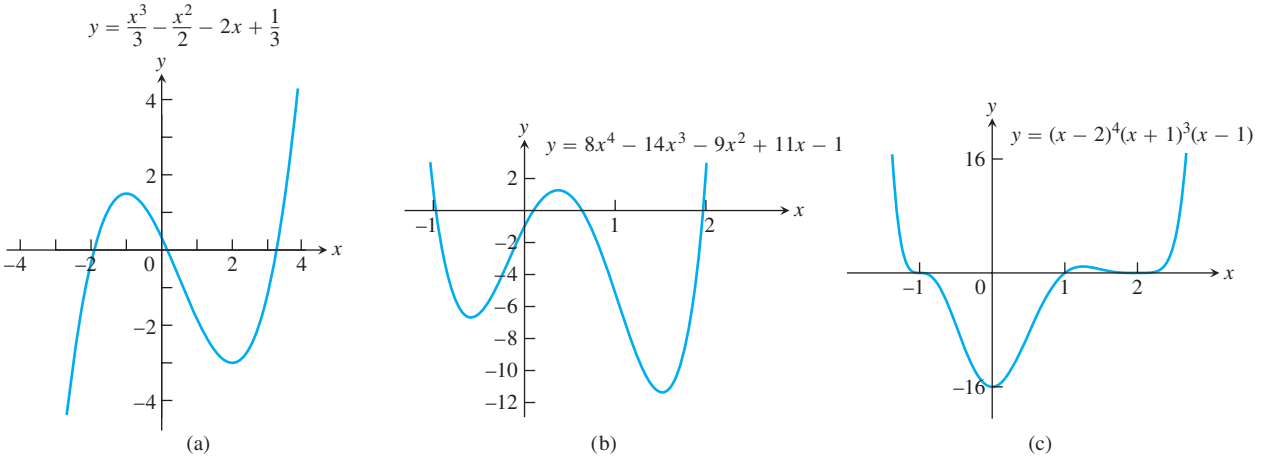

**FIGURE 1.18** Graphs of three polynomial functions.

leading coefficient $a_n \neq 0$ and $n > 0$, then $n$ is called the **degree** of the polynomial. Linear functions with $m \neq 0$ are polynomials of degree 1. Polynomials of degree 2, usually written as $p(x) = ax^2 + bx + c$, are called **quadratic functions**. Likewise, **cubic functions** are polynomials $p(x) = ax^3 + bx^2 + cx + d$ of degree 3. Figure 1.18 shows the graphs of three polynomials. Techniques to graph polynomials are studied in Chapter 4.

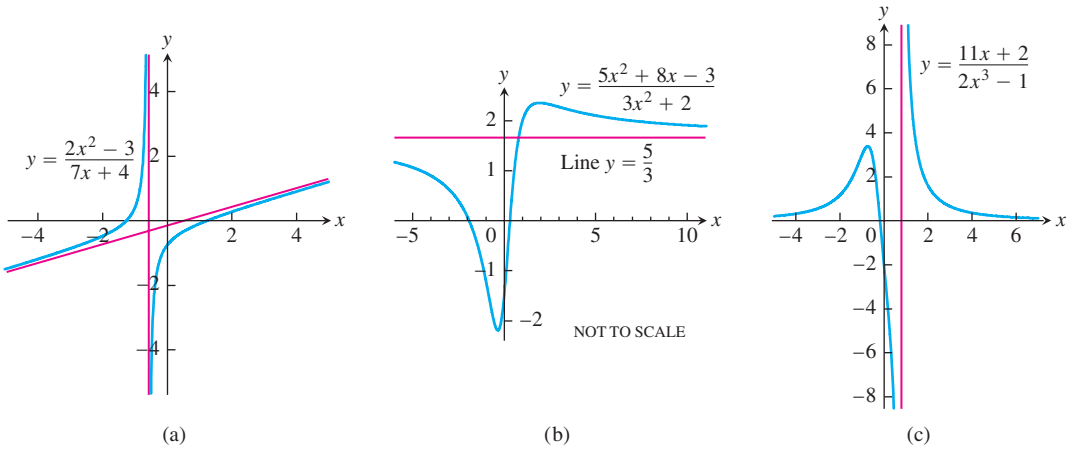

**FIGURE 1.19** Graphs of three rational functions. The straight red lines are called *asymptotes* and are not part of the graph.

**Rational Functions** A **rational function** is a quotient or ratio $f(x) = p(x)/q(x)$, where $p$ and $q$ are polynomials. The domain of a rational function is the set of all real $x$ for which $q(x) \neq 0$. The graphs of several rational functions are shown in Figure 1.19.

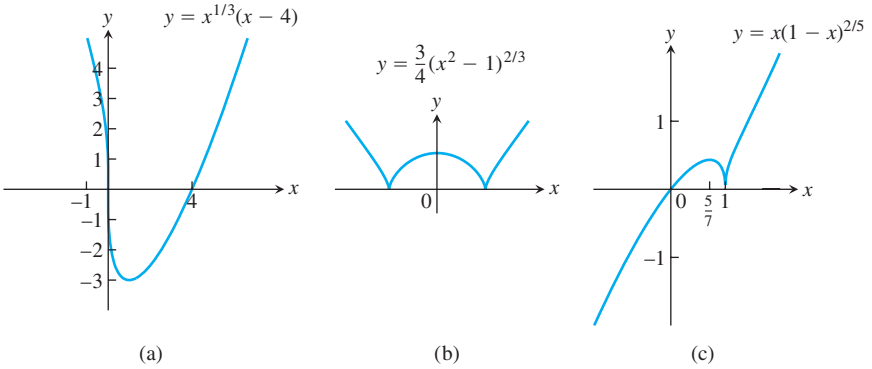

**FIGURE 1.20** Graphs of three algebraic functions.

**Algebraic Functions** Any function constructed from polynomials using algebraic operations (addition, subtraction, multiplication, division, and taking roots) lies within the class of **algebraic functions**. All rational functions are algebraic, but also included are more complicated functions (such as those satisfying an equation like $y^3 - 9xy + x^3 = 0$, studied in Section 3.7). Figure 1.20 displays the graphs of three algebraic functions.

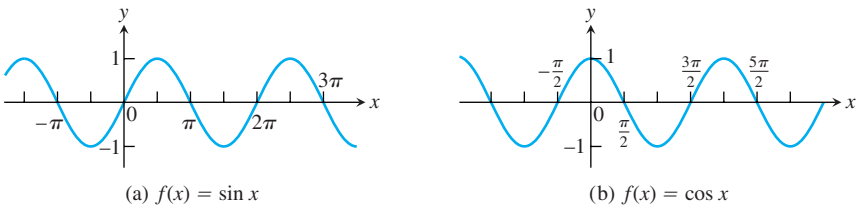

**FIGURE 1.21** Graphs of the sine and cosine functions.

**Trigonometric Functions** The six basic trigonometric functions are reviewed in Section 1.3. The graphs of the sine and cosine functions are shown in Figure 1.21.

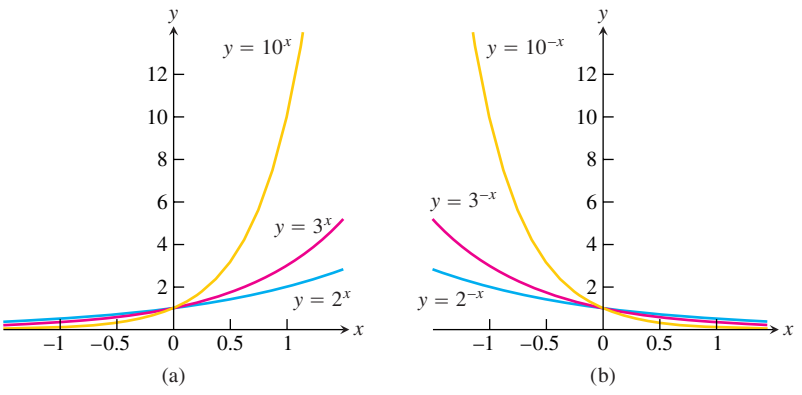

**FIGURE 1.22** Graphs of exponential functions.

**Exponential Functions** Functions of the form $f(x) = a^x$, where the base $a > 0$ is a positive constant and $a \neq 1$, are called **exponential functions**. All exponential functions have domain $(-\infty, \infty)$ and range $(0, \infty)$, so an exponential function never assumes the value 0. We discuss exponential functions in Section 1.5. The graphs of some exponential functions are shown in Figure 1.22.

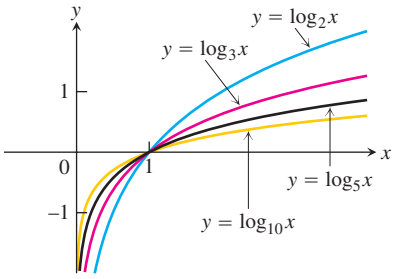

**FIGURE 1.23** Graphs of four logarithmic functions.

**Logarithmic Functions** These are the functions $f(x) = \log_a x$, where the base $a \neq 1$ is a positive constant. They are the *inverse functions* of the exponential functions, and we discuss these functions in Section 1.6. Figure 1.23 shows the graphs of four logarithmic functions with various bases. In each case the domain is $(0, \infty)$ and the range is $(-\infty, \infty)$.

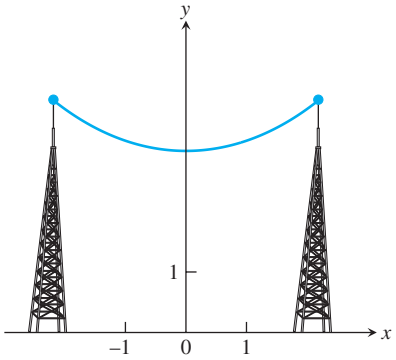


**FIGURE 1.24** Graph of a catenary or hanging cable. (The Latin word *catena* means "chain.")

**Transcendental Functions** These are functions that are not algebraic. They include the trigonometric, inverse trigonometric, exponential, and logarithmic functions, and many other functions as well. A particular example of a transcendental function is a **catenary**. Its graph has the shape of a cable, like a telephone line or electric cable, strung from one support to another and hanging freely under its own weight (Figure 1.24). The function defining the graph is discussed in Section 7.3.

## Exercises 1.1

### Functions

In Exercises 1–6, find the domain and range of each function.

**1.** $f(x) = 1 + x^2$

**2.** $f(x) = 1 - \sqrt{x}$

**3.** $F(x) = \sqrt{5x + 10}$

**4.** $g(x) = \sqrt{x^2 - 3x}$

**5.** $f(t) = \dfrac{4}{3 - t}$

**6.** $G(t) = \dfrac{2}{t^2 - 16}$

In Exercises 7 and 8, which of the graphs are graphs of functions of $x$, and which are not? Give reasons for your answers.

**7. a.**

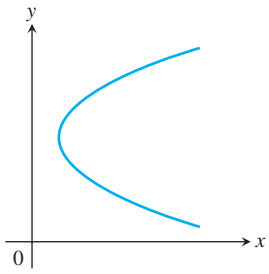


**b.**

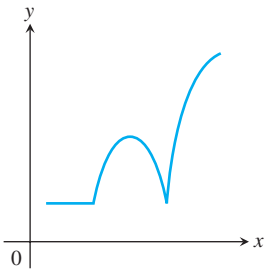


**8. a.**

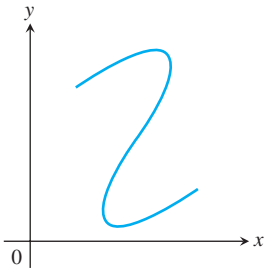


**b.**

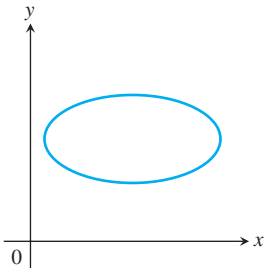


### Finding Formulas for Functions

**9.** Express the area and perimeter of an equilateral triangle as a function of the triangle's side length $x$.

**10.** Express the side length of a square as a function of the length $d$ of the square's diagonal. Then express the area as a function of the diagonal length.

**11.** Express the edge length of a cube as a function of the cube's diagonal length $d$. Then express the surface area and volume of the cube as a function of the diagonal length.

**12.** A point $P$ in the first quadrant lies on the graph of the function $f(x) = \sqrt{x}$. Express the coordinates of $P$ as functions of the slope of the line joining $P$ to the origin.

**13.** Consider the point $(x, y)$ lying on the graph of the line $2x + 4y = 5$. Let $L$ be the distance from the point $(x, y)$ to the origin $(0, 0)$. Write $L$ as a function of $x$.

**14.** Consider the point $(x, y)$ lying on the graph of $y = \sqrt{x - 3}$. Let $L$ be the distance between the points $(x, y)$ and $(4, 0)$. Write $L$ as a function of $y$.

## Functions and Graphs

Find the domain and graph the functions in Exercises 15–20.

**15.** $f(x) = 5 - 2x$ **16.** $f(x) = 1 - 2x - x^2$

**17.** $g(x) = \sqrt{|x|}$ **18.** $g(x) = \sqrt{-x}$

**19.** $F(t) = t/|t|$ **20.** $G(t) = 1/|t|$

**21.** Find the domain of $y = \dfrac{x + 3}{4 - \sqrt{x^2 - 9}}$.

**22.** Find the range of $y = 2 + \dfrac{x^2}{x^2 + 4}$.

**23.** Graph the following equations and explain why they are not graphs of functions of $x$.

**a.** $|y| = x$ **b.** $y^2 = x^2$

**24.** Graph the following equations and explain why they are not graphs of functions of $x$.

**a.** $|x| + |y| = 1$ **b.** $|x + y| = 1$

## Piecewise-Defined Functions

Graph the functions in Exercises 25–28.

**25.** $f(x) = \begin{cases} x, & 0 \le x \le 1 \\ 2 - x, & 1 < x \le 2 \end{cases}$

**26.** $g(x) = \begin{cases} 1 - x, & 0 \le x \le 1 \\ 2 - x, & 1 < x \le 2 \end{cases}$

**27.** $F(x) = \begin{cases} 4 - x^2, & x \le 1 \\ x^2 + 2x, & x > 1 \end{cases}$

**28.** $G(x) = \begin{cases} 1/x, & x < 0 \\ x, & 0 \le x \end{cases}$

Find a formula for each function graphed in Exercises 29–32.

**29. a.**

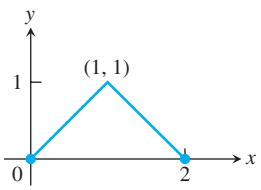


**b.**

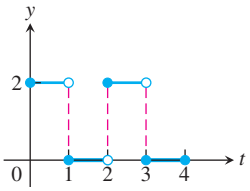


**30. a.**

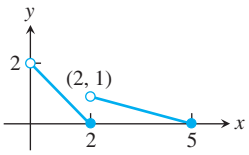


**b.**

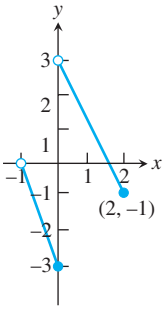


**31. a.**

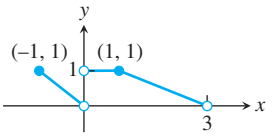


**b.**

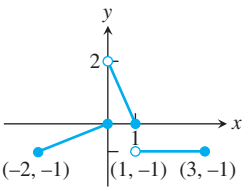


**32. a.**

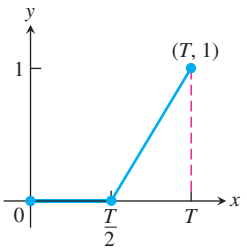


**b.**

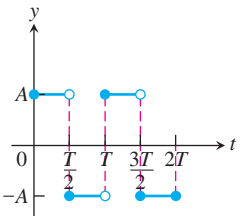


## The Greatest and Least Integer Functions

**33.** For what values of $x$ is

**a.** $\lfloor x \rfloor = 0$? **b.** $\lceil x \rceil = 0$?

**34.** What real numbers $x$ satisfy the equation $\lfloor x \rfloor = \lceil x \rceil$?

**35.** Does $\lceil -x \rceil = -\lfloor x \rfloor$ for all real $x$? Give reasons for your answer.

**36.** Graph the function

$$f(x) = \begin{cases} \lfloor x \rfloor, & x \ge 0 \\ \lceil x \rceil, & x < 0. \end{cases}$$

Why is $f(x)$ called the *integer part* of $x$?

## Increasing and Decreasing Functions

Graph the functions in Exercises 37–46. What symmetries, if any, do the graphs have? Specify the intervals over which the function is increasing and the intervals where it is decreasing.

**37.** $y = -x^3$ **38.** $y = -\dfrac{1}{x^2}$

**39.** $y = -\dfrac{1}{x}$ **40.** $y = \dfrac{1}{|x|}$

**41.** $y = \sqrt{|x|}$ **42.** $y = \sqrt{-x}$

**43.** $y = x^3/8$ **44.** $y = -4\sqrt{x}$

**45.** $y = -x^{3/2}$ **46.** $y = (-x)^{2/3}$

## Even and Odd Functions

In Exercises 47–58, say whether the function is even, odd, or neither. Give reasons for your answer.

**47.** $f(x) = 3$ **48.** $f(x) = x^{-5}$

**49.** $f(x) = x^2 + 1$ **50.** $f(x) = x^2 + x$

**51.** $g(x) = x^3 + x$ **52.** $g(x) = x^4 + 3x^2 - 1$

**53.** $g(x) = \dfrac{1}{x^2 - 1}$ **54.** $g(x) = \dfrac{x}{x^2 - 1}$

**55.** $h(t) = \dfrac{1}{t - 1}$ **56.** $h(t) = |t^3|$

**57.** $h(t) = 2t + 1$ **58.** $h(t) = 2|t| + 1$

## Theory and Examples

**59.** The variable $s$ is proportional to $t$, and $s = 25$ when $t = 75$. Determine $t$ when $s = 60$.

**60. Kinetic energy** The kinetic energy $K$ of a mass is proportional to the square of its velocity $v$. If $K = 12{,}960$ joules when $v = 18$ m/sec, what is $K$ when $v = 10$ m/sec?

**61.** The variables $r$ and $s$ are inversely proportional, and $r = 6$ when $s = 4$. Determine $s$ when $r = 10$.

**62. Boyle's Law** Boyle's Law says that the volume $V$ of a gas at constant temperature increases whenever the pressure $P$ decreases, so that $V$ and $P$ are inversely proportional. If $P = 14.7$ lbs/in$^2$ when $V = 1000$ in$^3$, then what is $V$ when $P = 23.4$ lbs/in$^2$?

**63.**

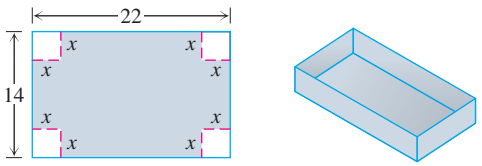

A box with an open top is to be constructed from a rectangular piece of cardboard with dimensions 14 in. by 22 in. by cutting out equal squares of side $x$ at each corner and then folding up the sides as in the figure. Express the volume $V$ of the box as a function of $x$.

**64.**

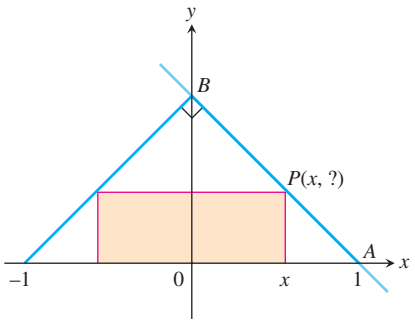

The accompanying figure shows a rectangle inscribed in an isosceles right triangle whose hypotenuse is 2 units long.

**a.** Express the $y$-coordinate of $P$ in terms of $x$. (You might start by writing an equation for the line $AB$.)

**b.** Express the area of the rectangle in terms of $x$.

In Exercises 65 and 66, match each equation with its graph. Do not use a graphing device, and give reasons for your answer.

**65. a.**

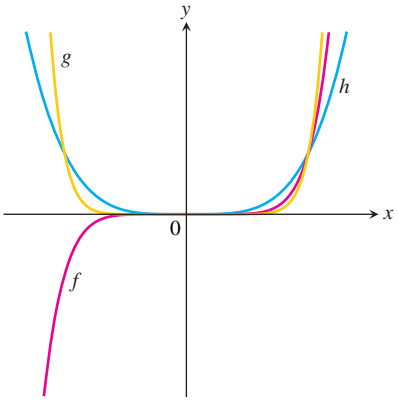

$y = x^4$ **b.** $y = x^7$ **c.** $y = x^{10}$

**66. a.**

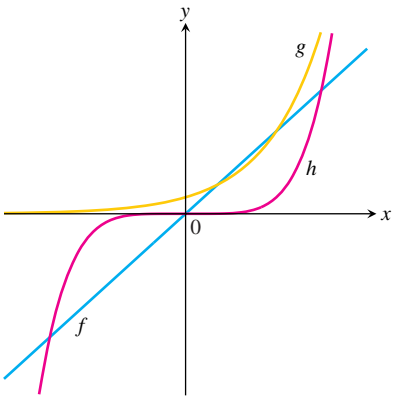

$y = 5x$ **b.** $y = 5^x$ **c.** $y = x^5$

T **67. a.** Graph the functions $f(x) = x/2$ and $g(x) = 1 + (4/x)$ together to identify the values of $x$ for which

$$\frac{x}{2} > 1 + \frac{4}{x}.$$

**b.** Confirm your findings in part (a) algebraically.

T **68. a.** Graph the functions $f(x) = 3/(x - 1)$ and $g(x) = 2/(x + 1)$ together to identify the values of $x$ for which

$$\frac{3}{x - 1} < \frac{2}{x + 1}.$$

**b.** Confirm your findings in part (a) algebraically.

**69.** For a curve to be *symmetric about the x-axis*, the point $(x, y)$ must lie on the curve if and only if the point $(x, -y)$ lies on the curve. Explain why a curve that is symmetric about the $x$-axis is not the graph of a function, unless the function is $y = 0$.

**70.** Three hundred books sell for \$40 each, resulting in a revenue of (300)(\$40) = \$12,000. For each \$5 increase in the price, 25 fewer books are sold. Write the revenue $R$ as a function of the number $x$ of \$5 increases.

**71.** A pen in the shape of an isosceles right triangle with legs of length $x$ ft and hypotenuse of length $h$ ft is to be built. If fencing costs \$5/ft for the legs and \$10/ft for the hypotenuse, write the total cost $C$ of construction as a function of $h$.

**72.**

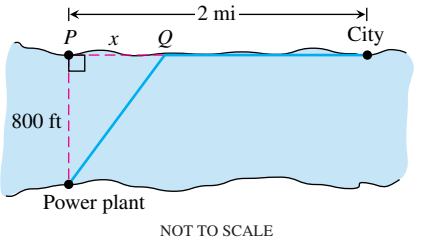

**Industrial costs** A power plant sits next to a river where the river is 800 ft wide. To lay a new cable from the plant to a location in the city 2 mi downstream on the opposite side costs \$180 per foot across the river and \$100 per foot along the land.

**a.** Suppose that the cable goes from the plant to a point $Q$ on the opposite side that is $x$ ft from the point $P$ directly opposite the plant. Write a function $C(x)$ that gives the cost of laying the cable in terms of the distance $x$.

**b.** Generate a table of values to determine if the least expensive location for point $Q$ is less than 2000 ft or greater than 2000 ft from point $P$.