Graphical method of capillary-tube selection

13-

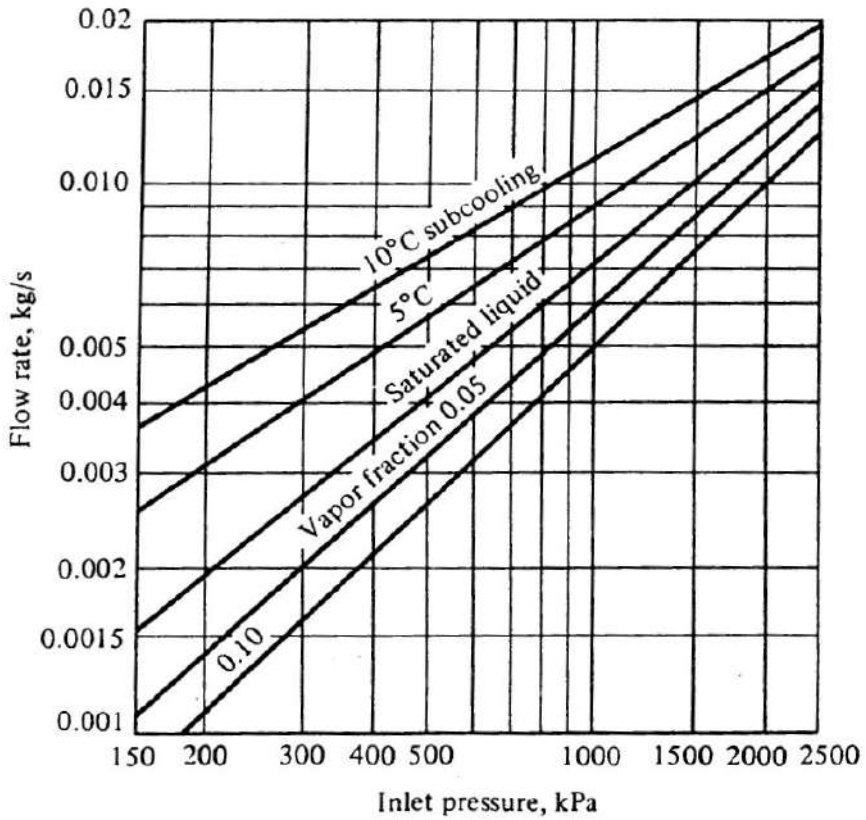

Figure 13-7 Flow rate of refrigerant 12 or 22 through a capillary tube 1.63 mm in diameter and 2.03 m long under choked-flow conditions.

7 Graphical method of capillary-tube selection Graphs[2] to facilitate the selection of capillary tubes are based on data by Hopkins[3] and revised with data by Whitesel.[7,8] The first graph (Fig. 13-7) presents the refrigerant flow rate as a function of

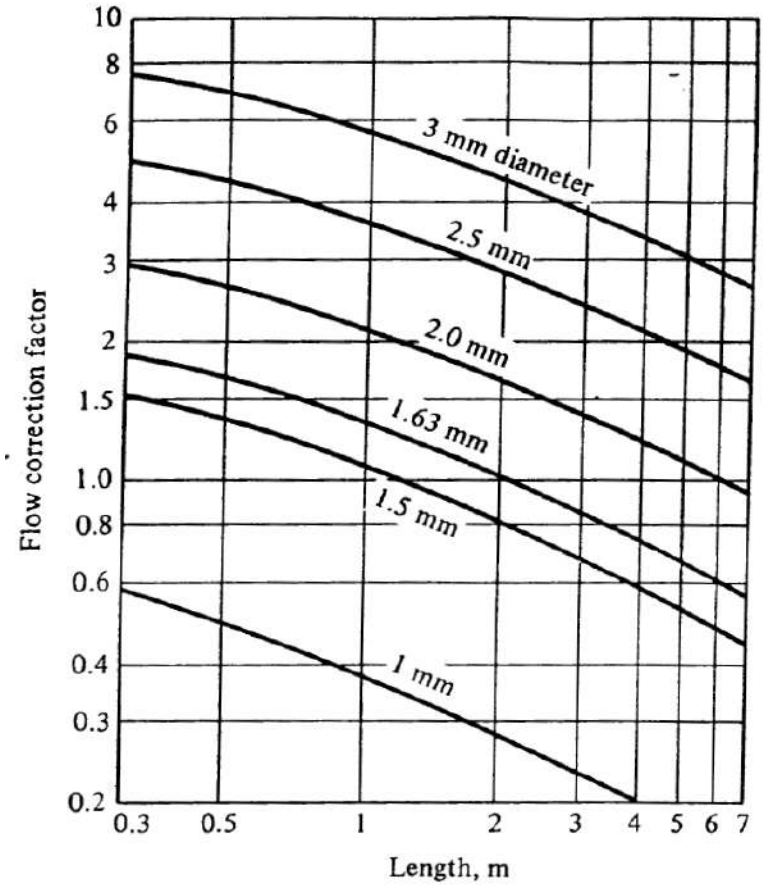

Figure 13-8 Correction factors to be applied to Fig. 13-7 for other diameters and lengths of capillary tubes.

Ammar Abdulkadhim (M.Sc.)
E-mail: AmmarAbdulkadhim@mustaqbal-college.edu.iq

Procedure for solving the Capillary Tubes Problems using Graphical Method

Example: A capillary tube is to be selected to throttle 0.011 kg/sec of refrigerant R – 12 at condensing pressure of 960 kPa and a temperature of 35 C to an evaporator at -20 C. select the bore and length of the capillary tube.

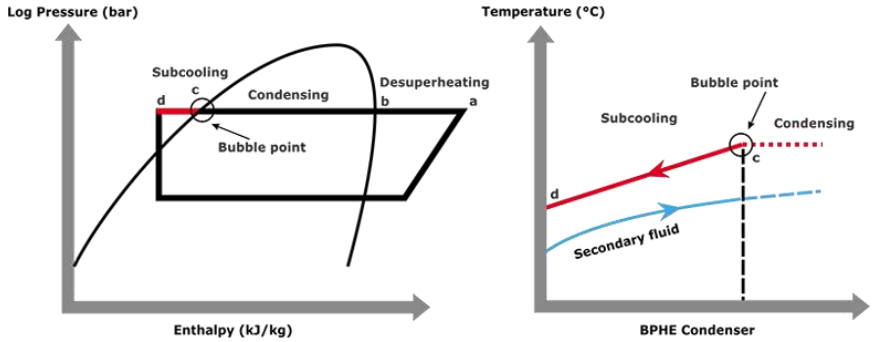

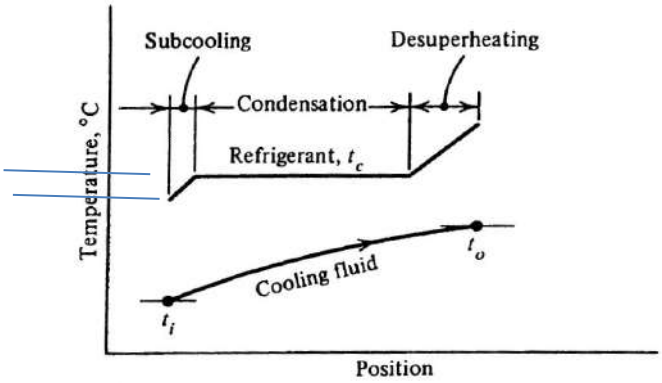

Figure 12-14 Temperature distributions in a condenser.

From table R – 12, table of the thermophysical properties

At P=960 kPa we can find out T=40 C but $T_{entering}$=35 C

Subcooling = 40-35=5 C

From figure13.7 at P=960 kPa and 5 C subcooling

From Fig. 13.7; mass flow rate=0.0088 kg/s

Correction factor = actual flow rate/figure flow rate = 0.011/0.0088 = **1.25**

Now, figure 13.8;

Diameter [mm]	Length [m]
1.5	**0.7**
1.63	**1.2**
2	**4**